Surveying-II

CE-207 (T)

CONTOURING

Lecture No 7

Department of civil engineering
UET Peshawar

Lecturer
Engr. Muhammad Rizwan

Contouring

- An imaginary line on the ground surface joining the points of equal elevation is known as contour.
- In other words, contour is a line in which the ground surface is intersected by a level surface obtained by joining points of equal elevation. For example, the line of intersection of the water surface of a still lake or pond with the surrounding ground represents a contour line.
- This line on the map represents a contour and is called contour line.

Contour Map

- A map showing contour lines is known as Contour map.
- A contour map gives an idea of the altitudes of the surface features as well as their relative positions in plan serves the purpose of both, a plan and a section.

Contouring

- The process of tracing contour lines on the surface of the earth is called Contouring.

Contouring

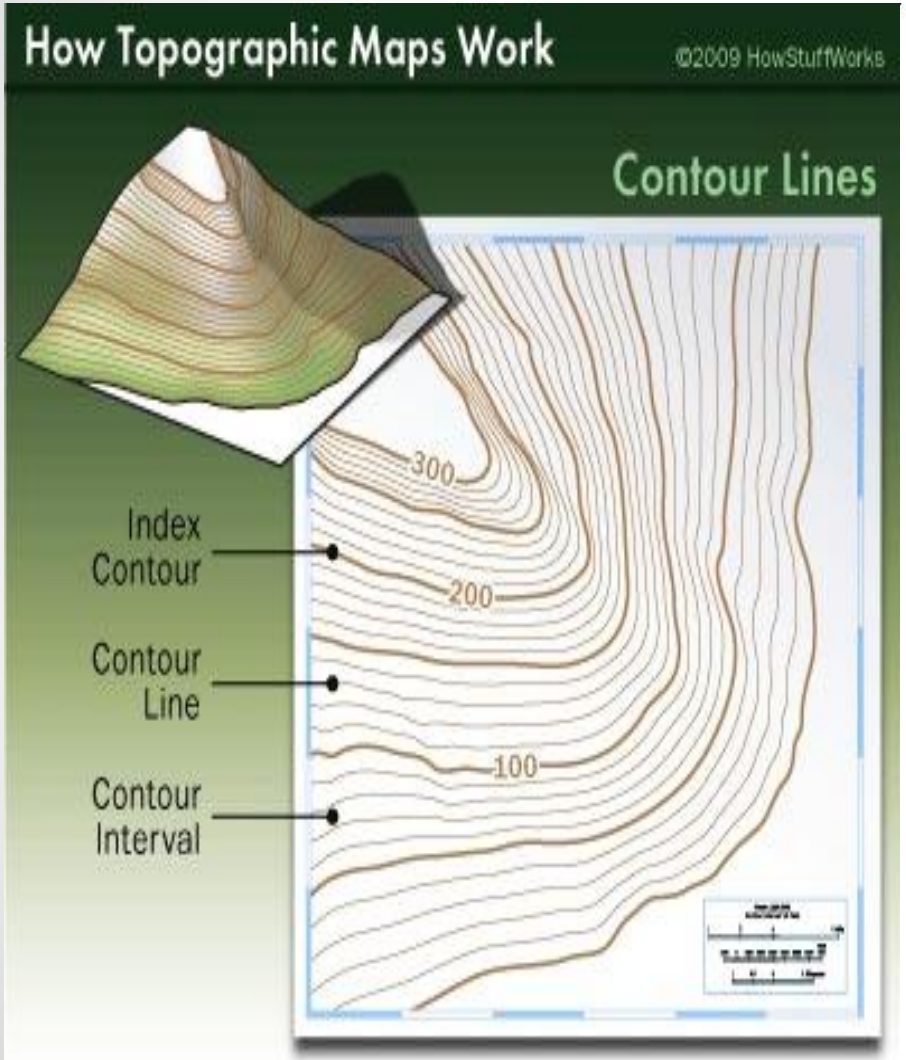

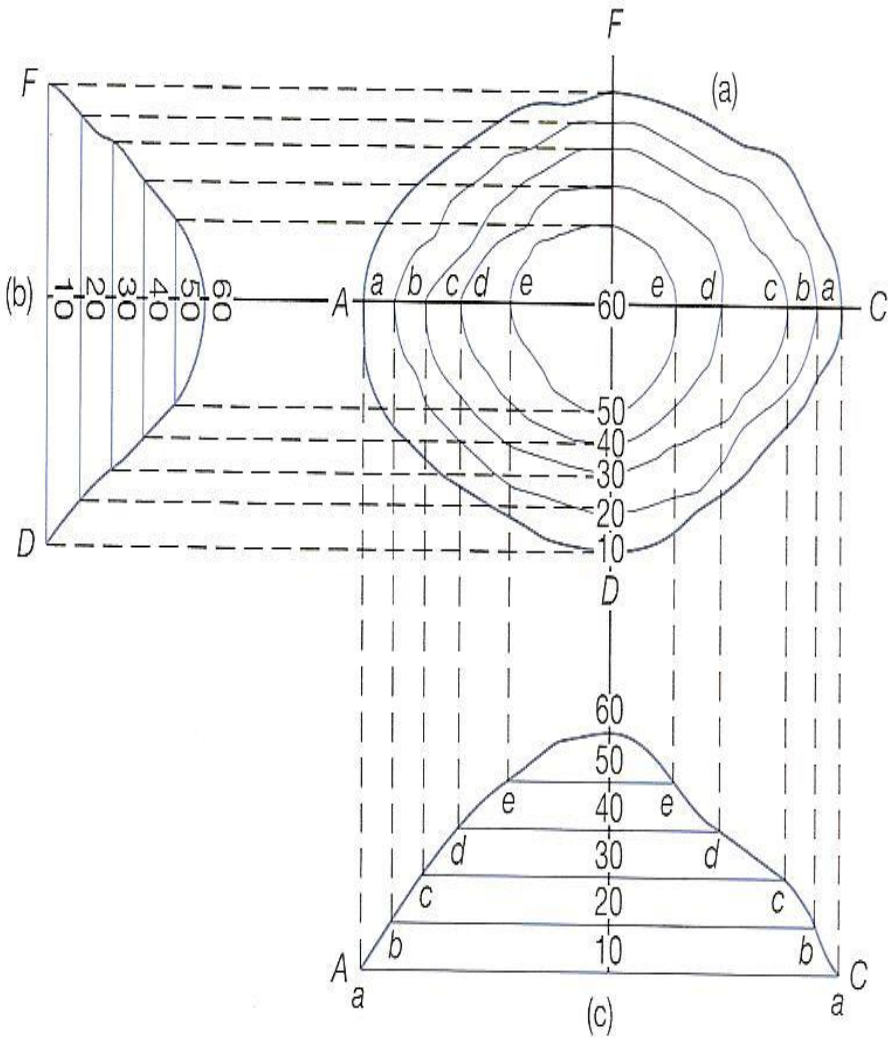

How Topographic Maps Work
©2009 HowStuffWorks
Contour Lines
Index Contour
Contour Line
Contour Interval
300
200
100

(a)
(b)
(c)
F
D
A
C
a
b
c
d
e
60
50
40
30
20
10

Contouring

Purpose Of Contouring

Contour survey is carried out at the starting of any engineering project such as a road, a railway, a canal, a dam, a building etc.

a) For preparing contour maps in order to select the most economical or suitable site.

b) To locate the alignment of a canal so that it should follow a ridge line.

c) To mark the alignment of roads and railways so that the quantity of earthwork both in cutting and filling should be minimum.

d) It facilitates depiction of the relief of terrain in a two dimensional plan or map.

Contouring

Contour interval

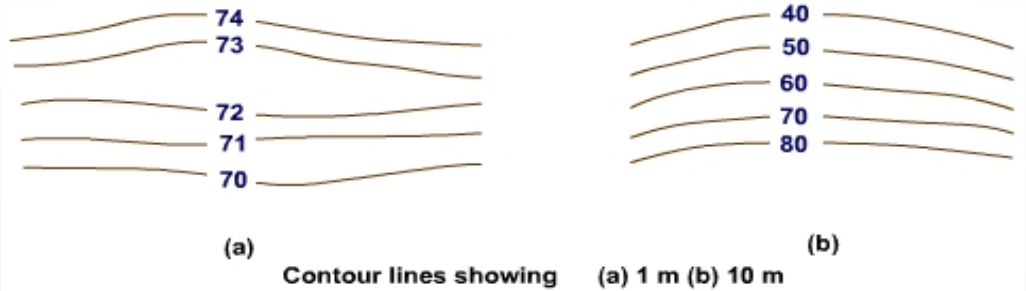

- The constant vertical distance between two consecutive contours is called the contour interval.
- The difference in elevation between successive contour lines on a given map is fixed.

Horizontal equivalent

- The horizontal distance between any two adjacent contours is called as horizontal equivalent.
- the horizontal equivalent in a slope of 1 in 5 (fig b)would be 50 m. Thus, horizontal equivalent depends upon the slope of the ground and required grade for construction of a road, canal and contour interval.
- The contour interval is constant between the consecutive contours while the horizontal equivalent is variable and depends upon the slope of the ground.

Contour lines showing (a) 1 m (b) 10 m

Contouring

Factors on which contour -interval depends

The contour interval depends upon the following factors:-

i) The Nature of the Ground In flat and uniformly sloping country, the contour interval is small , but in broken and mountainous region the contour interval should be large otherwise the contours will come too close to each other.

ii) The Purpose and extent of the survey. Contour interval is small if the area to be surveyed is small and the maps are required to be used for the design work or for determining the quantities of earth work etc. While wider interval shall have to be kept for large areas and comparatively less important works.

iii) The Scale of the Map. The contour interval should be in the inverse ratio to the scale of the map i.e. the smaller the scale, the greater is the contour interval.

iv) Time and Expense of Field and Office work. The smaller the interval, the greater is the amount of field-work and plotting work.

Contouring

Common values of the contour -interval

- The following are the common values of the contour interval adopted for various purposes:-

i)For large scale maps of flat country,

For building sites, for detailed design work and

for calculation of quantities of earth work; **0.2 to 0.5 m**

ii) For reservoirs and town planning schemes; **0.5 to 2m.**

iii) For location surveys. **2 to 3m**

iv) For small scale maps of broken country and general topographic work; **3m,5m,10m,or 25m**

Contouring

Characteristics of Contours

1) All points in a contour line have the same elevation.

2) Flat ground is indicated where the contours are widely separated and steep slope where they run close together.

3) A uniform slope is indicated when the contour lines are uniformly spaced

4) A plane surface when they are straight, parallel and equally spaced.

5)

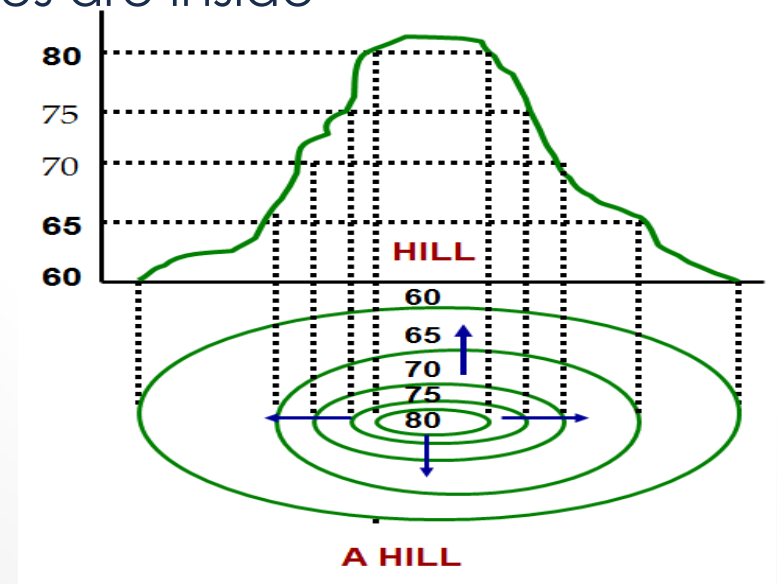

A series of closed contour lines on the map represent a hill , if the higher values are inside

Contouring

Characteristics of Contours

6)

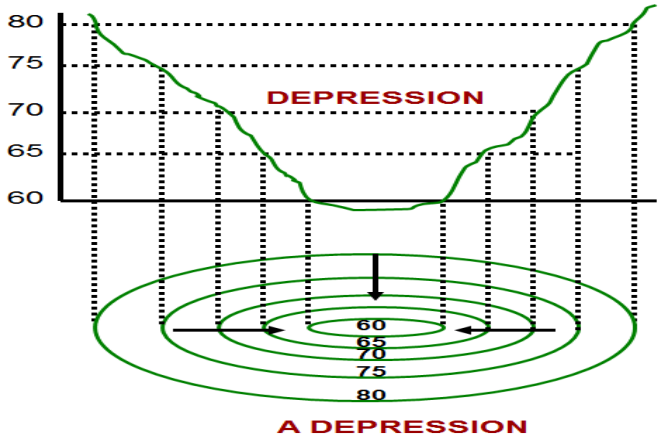

A series of closed contour lines on the map indicate a depression if the higher values are outside.

7)

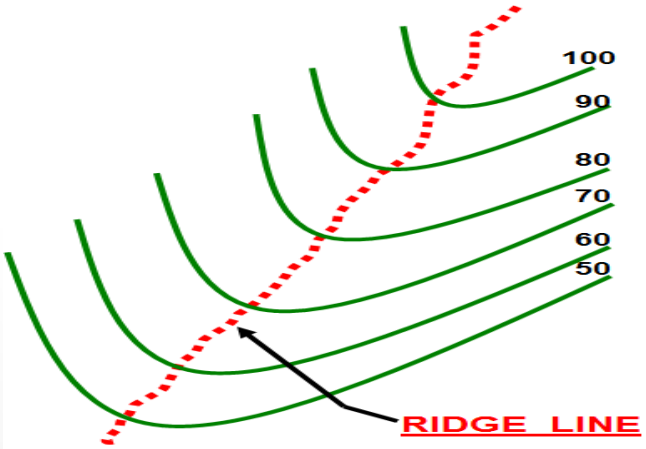

Contour line cross ridge or valley line at right angles. If the higher values are inside the bend or loop in the contour, it indicates a Ridge.

Contouring

Characteristics of Contours

8)

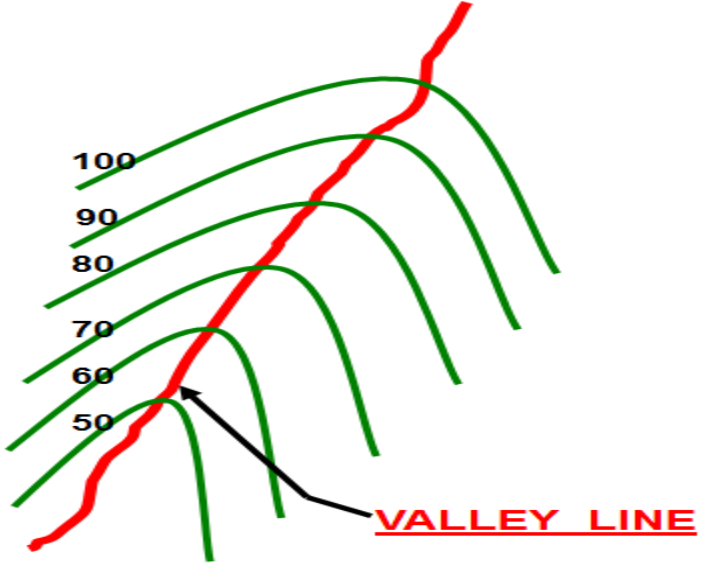

Contour line cross ridge or valley line at right angles. If the higher values are outside the bend, it represents a Valley

9) Contours cannot end anywhere but close on themselves either within or outside the limits of the map.

Contouring

Characteristics of Contours

10)

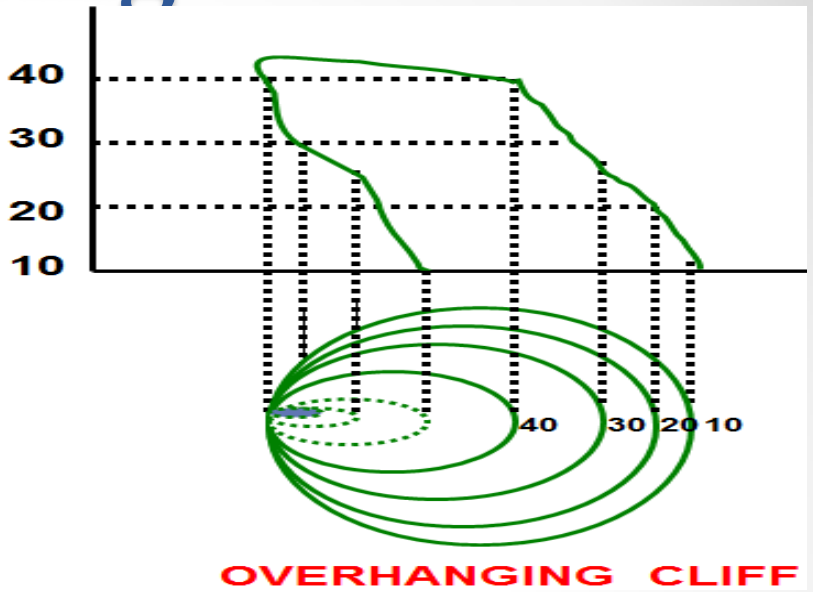

Contour lines cannot merge or cross one another on map except in the case of an overhanging cliff.

11)

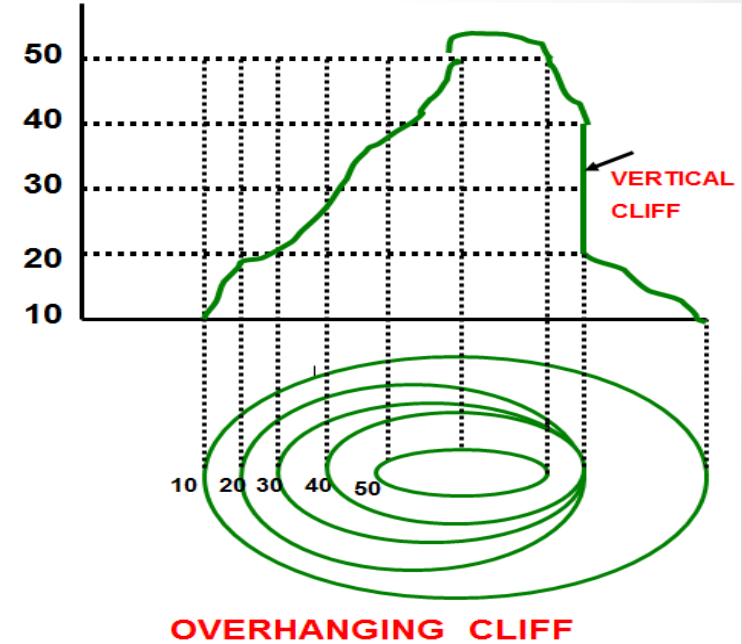

Contour lines never run into one another except in the case of a vertical cliff. In this case ,several contours coincide and the horizontal equivalent becomes zero.

Contouring

Characteristics of Contours

12)

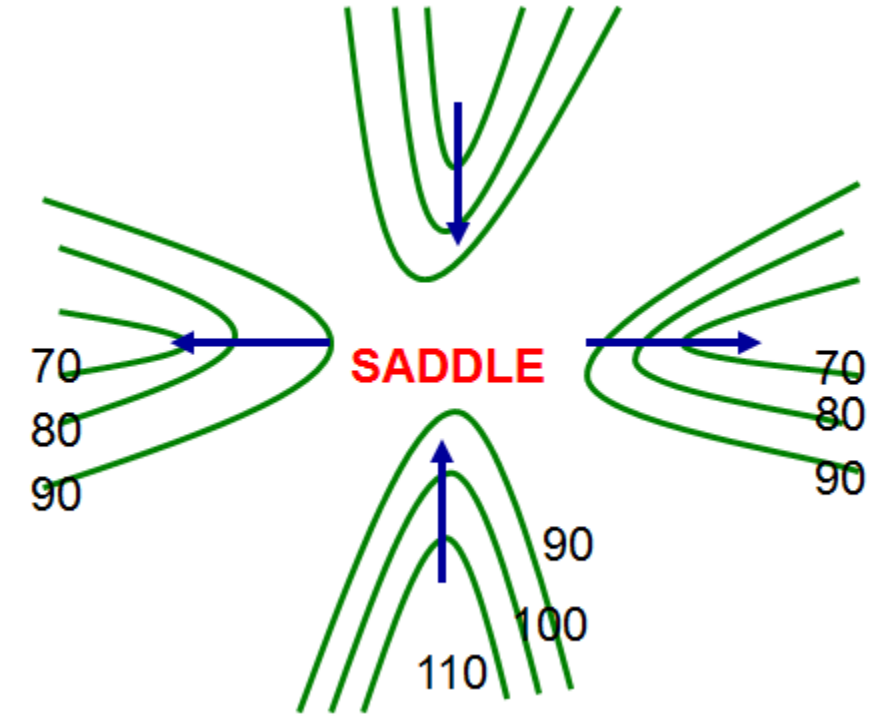

Depressions between summits is called a saddle. It is represented by four sets of contours as shown.

- It represents a dip in a ridge or the junction of two ridges. And in the case of a mountain range ,it takes the form of a pass .
- Line passing through the saddles and summits gives water shed line.

Contouring

Methods of contouring

- There are mainly two methods of locating contours:-

1) Direct Method and

2) Indirect Method.

1)

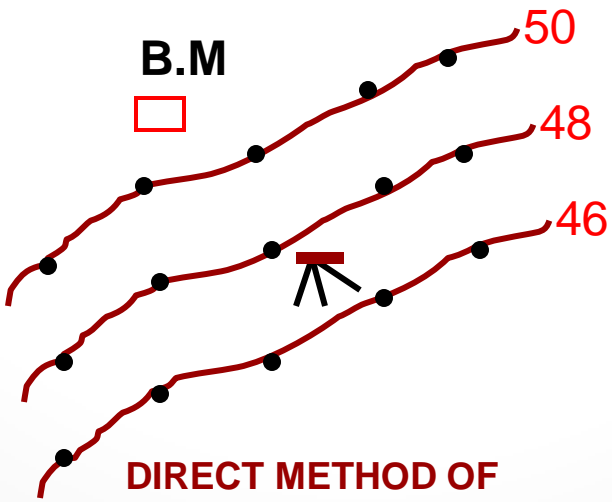

Direct Method:

- In this method, the contours to be located are directly traced out in the field by locating and marking a number of points on each contour. These points are then surveyed and plotted on plan and the contours drawn through them.

DIRECT METHOD OF CONTOURING

Contouring

Methods of contouring

1) Direct Method:

- This method is most accurate but very slow and tedious as a lot of time is wasted in searching points of the same elevation for a contour.
- This is suitable for small area and where great accuracy is required

Procedure:

- To start with, a temporary B.M is established near the area to be surveyed with reference to a permanent B.M by fly leveling.
- The level is then set up in such a position so that the maximum number of points can be commanded from the instrument station.
- The height of instrument is determined by taking a back sight on the B.M. and adding it to the R.L. of bench mark.
- The staff reading required to fix points on the various contours is determined by subtracting the R.L. of each of the contours from the height of instrument.

Contouring

Methods of contouring

1) Direct Method: Procedure: Example:

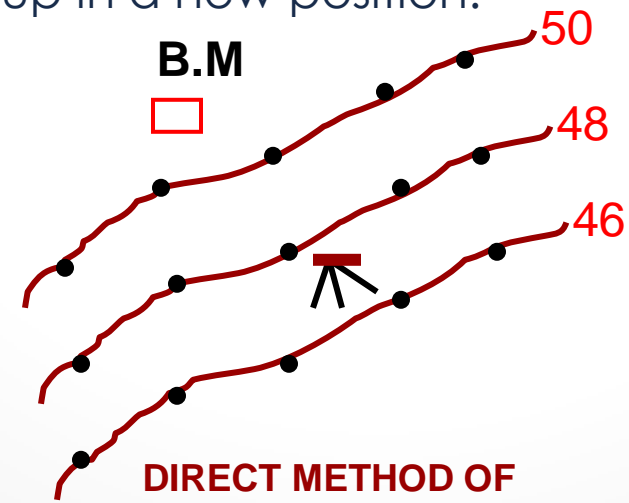

- If the height of instrument is 82.48m., then the staff readings required to locate 82, 81 and 80m contours are 0.48, 1.48 and 2.48m respectively.
- The staff is held on an approximate position of point and then moved up and down the slope until the desired reading is obtained. The point is marked with a peg.
- Similarly various other points are marked on each contour. The line joining all these points give the required contour.
- It may be noted that one contour is located at a time.
- Having fixed the contours within the range of the instrument, the level is shifted and set up in a new position.

DIRECT METHOD OF CONTOURING

Methods of contouring

1) Direct Method: Example:

Procedure:

- The new height of instrument and the required staff readings are then calculated in a similar manner and the process repeated till all the contours are located.
- The positions of the contour points are located suitably either simultaneous with levelling or afterwards.
- A theodolite , a compass or a plane table traversing is usually adopted for locating these points.

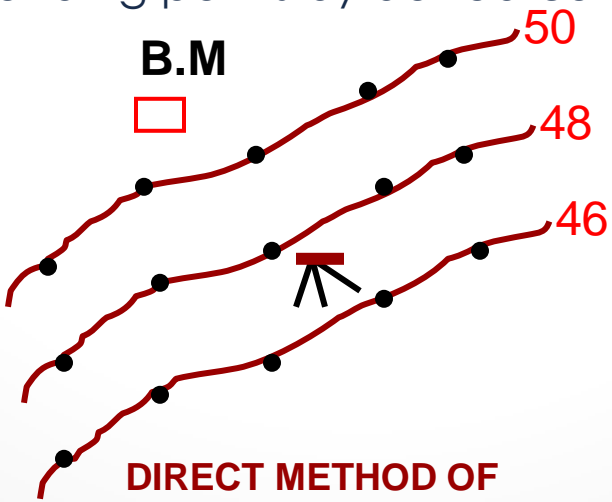

- The points are then plotted on the plan and the contours drawn by joining the corresponding points by dotted curved lines.

DIRECT METHOD OF CONTOURING

Contouring

Methods of contouring

Direct Method By Radial Lines

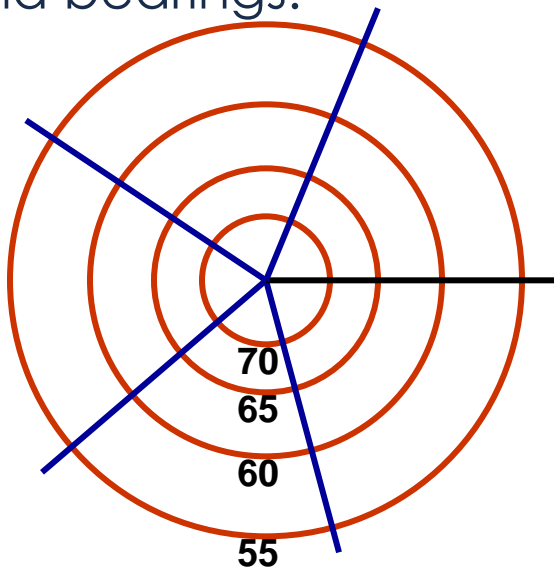

- This method is suitable for small areas, where a single point in the centre can command the whole area.
- Radial lines are laid out from the common centre by theodolite or compass and their positions are fixed up by horizontal angles and bearings.

RADIAL LINES METHOD OF CONTOURING

Contouring

Methods of contouring

Direct Method By Radial Lines

- Temporary bench marks are first established at the centre and near the ends of the radial lines .

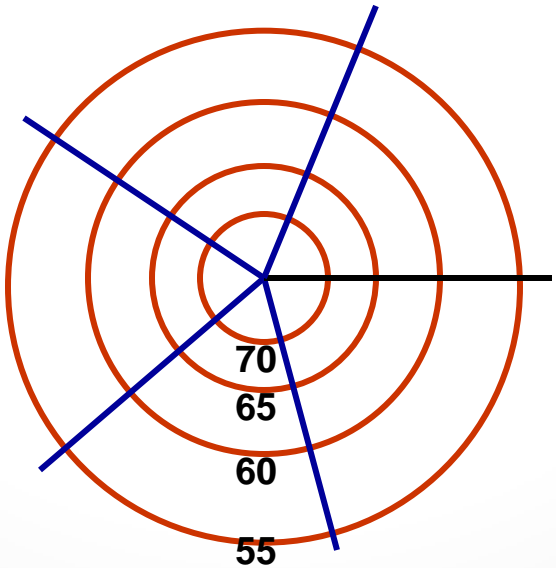

- The contour points are then located and marked on these lines and their positions are determined by measuring their distances along the radial lines.
- They are then plotted on the plan and the contours drawn by joining all the corresponding points with the help of a plane table instrument.

RADIAL LINES METHOD OF CONTOURING

Contouring

Methods of contouring

2. Indirect Method:

- In this method the points located and surveyed are not necessarily on the contour lines but the **spot levels** are taken along the series of lines laid out over the area .
- The spot levels of the several representative points representing hills, depressions, ridge and valley lines and the changes in the slope all over the area to be contoured are also observed.
- Their positions are then plotted on the plan and the contours drawn by interpolation.
- This method of contouring is also known as contouring by spot levels.
- This method is commonly employed in all kinds of surveys as this is cheaper, quicker and less tedious as compared to direct method.

Contouring

Methods of contouring

2. Indirect Method:

There are mainly three method of contouring in indirect method:

(i) By Squares.

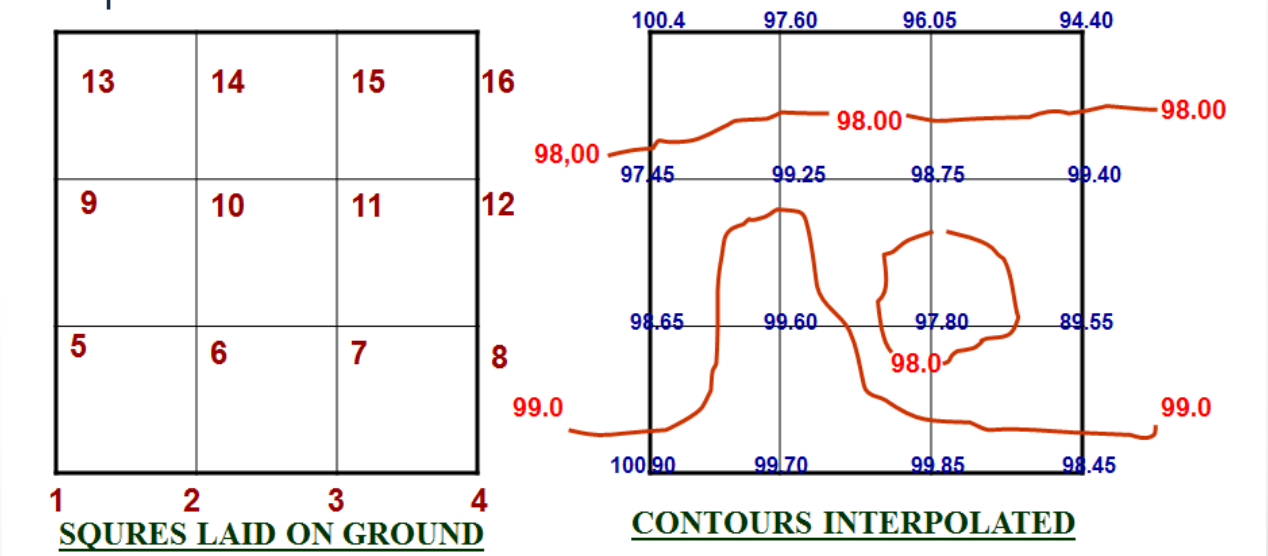

- In this method, the whole area is divided into number of squares, the side of which may vary from 5m to 30m depending upon the nature of the ground and the contour interval. The square need not be of the same size throughout.
- The corners of the squares are pegged out and the reduced levels of these points are determined with a level.

Contouring

Methods of contouring

2. Indirect Method:

There are mainly three method of contouring in indirect method:

II)By Tacheometric method:

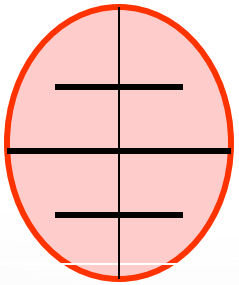

- A techeometer is a transit theodolite having a diaphragm fitted with two stadia wires, one above and other below the central wire.
- The horizontal distance between the instrument and staff station may be determined by multiplying the difference of the staff readings of the upper and lower stadia wires with the stadia constant of the instrument, which is usually 100.
- Thus the techeometer is used for both the vertical as well as horizontal measurements.

Stadia Wires at Diaphragm

Contouring

Methods of contouring

2. Indirect Method:

II)By Tacheometric method:

- This method is most suitable in hilly areas as the number of stations which can be commanded by a techeometer is far more than those by a level and thus the number of instrument settings are considerably reduced.

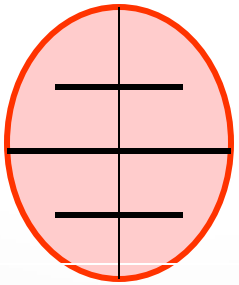

- A number of radial lines are laid out at a known angular interval and representative points are marked by pegs along these radial lines.
- Their elevations and distances are then calculated and plotted on the plan and the contour lines are then interpolated

Stadia Wires at Diaphragm

Contouring

Interpolation of contours

- The process of spacing the contours proportionally between the plotted ground – points is termed as interpolation of contours .
- This becomes necessary in the case of indirect contouring as only the spot levels are taken in this method.
- While interpolation of contours the ground between any two points is assumed to be uniformly sloping.

There are three main methods of interpolation:

1) By Estimation:

2) By arithmetical calculation:

3) By Graphical method:

1) By Estimation: The position of the contour points between ground - points are estimated roughly and the contours are then drawn through these points. This is a rough method and is suitable for small scale maps.

Contouring

Interpolation of contours

2) By arithmetical calculation:

This is very tedious but accurate method and is used for small areas where accurate results are necessary. The contours are interpolated as under:

- Suppose A and B are two points at a distance of 30 m and the reduced level of A and B are 25.45m and 27.54m respectively.
- Taking the contour interval as 1m, 26 and 27 m contours may be interpolated in between A and B.
- The difference of level between A and B is 2.09m.
- The difference of level between A and 26m,and A and 27m is 0.55mand 1.55 m respectively.
- Therefore the horizontal distance between A and 26 m contour =0.55/2.09 x 30m and Between A and 27 m contour =1.55/2.09 x 30m.
- These distances are then plotted to scale on the map.

Interpolation of contours

3) By Graphical method

- Graphical method of interpolation is simpler as compared to arithmetical method and also the results obtained are accurate. Out of several graphical methods, the most common is as given below:

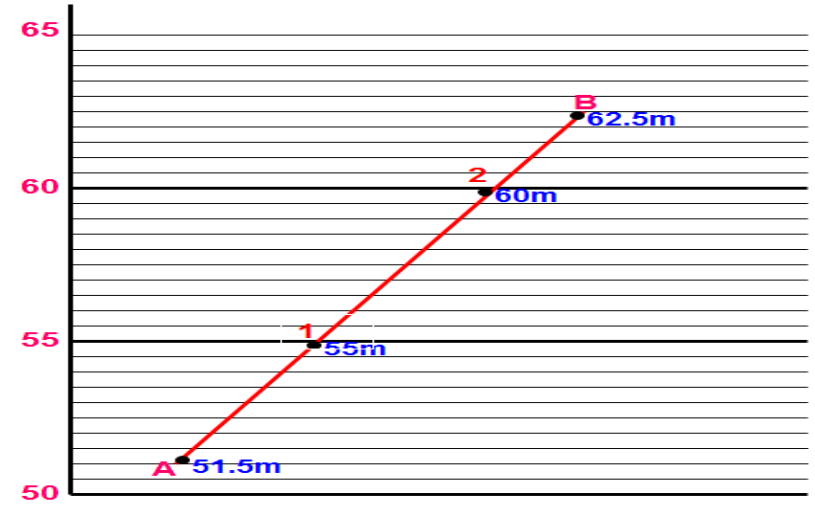

- As shown in the fig. suppose the contour interval is 5m, then on a piece of tracing cloth, a number of parallel lines spaced at 0.5 m (usually 1/10th of the contour interval) are drawn. Every tenth line being made thick.
- Suppose it is required to interpolate contours between two points A and B of elevation 51.5m and 62.5m respectively.

Contouring

Interpolation of contours

3) By Graphical method

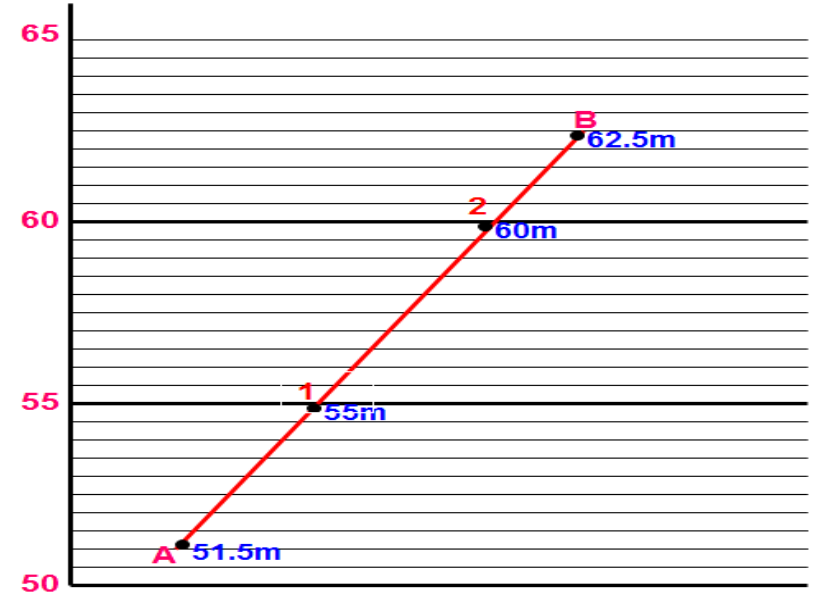

- If the bottom line represents an elevation of 50m. Then the successive thick lines will represent 55m, 60m and 65m, etc.
- Place the tracing cloth so that the point A is on the third line from the bottom, now move the tracing cloth until B is on the fifth line above the 60m thick line.
- The intersection of the thick lines 1 and 2 representing elevations of 55m and 60 m and the line AB give the position of the points on the 55m and 60m contours respectively and are pricked through on the plan with a pin.

Contouring

Drawing The Contour Lines

- Contour lines are drawn as fine and smooth free hand curved lines.
- Sometimes they are represented by broken lines .
- They are inked in either in black or brown colour.
- A drawing pen gives a better line than a writing pen and French curves should be used as much as possible.
- Every fifth contour is made thicker than the rest.
- The elevation of contours must be written in a uniform manner, either on the higher side or in a gap left in the line .
- When the contour lines are very long, their elevations are written at two or three places along the contour .In the case of small scale maps, it is sufficient to figure every fifth contour.

Contouring

Uses of contour map

(i) A contour map furnishes information regarding the features of the ground , whether it is flat, undulating or mountainous.

(ii) From a contour map , sections may be easily drawn in any direction

(iii) Intervisibility between two ground points plotted on map can be ascertained

(iv) It enables an engineer to approximately select the most economical or suitable site for an engineering project such as a road, a railway, a canal or a pipe line etc.

(v) A route of a given grade can be traced on the map.

(vi) Catchment area and capacity of a reservoir may be determined from the contour map.

(vii) Contour map may be used to determine the quantities of earth work.