Source Transformation:-

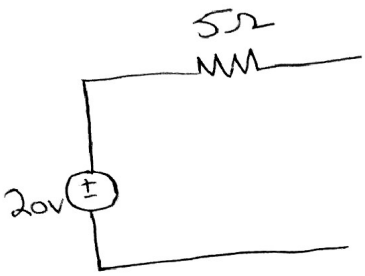

Numerical 1:-

Transform a voltage source of 20V with an internal resistance of 5Ω to a current source. Refer to the fig below:-

Soln:-

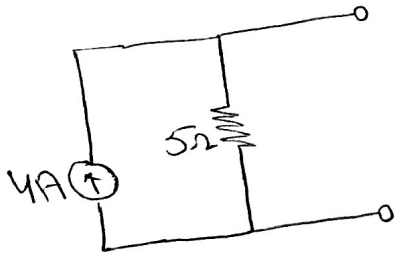

$$I = \frac{V}{R_{se}} = \frac{20}{5} = 4A$$ (with internal resistance same as R_{se})

Numerical 2:-

convert the given current source of 50A with internal resistance of 10Ω to the equivalent voltage source.

Soln:-

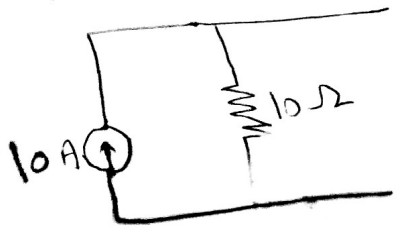

$$V = I \times R_{sh} = 50 \times 10 = 500V$$

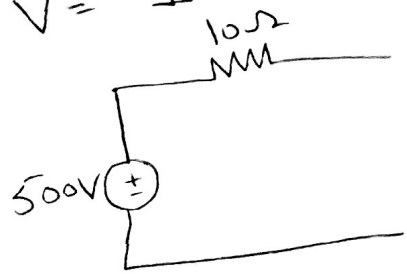

Numerical 3:

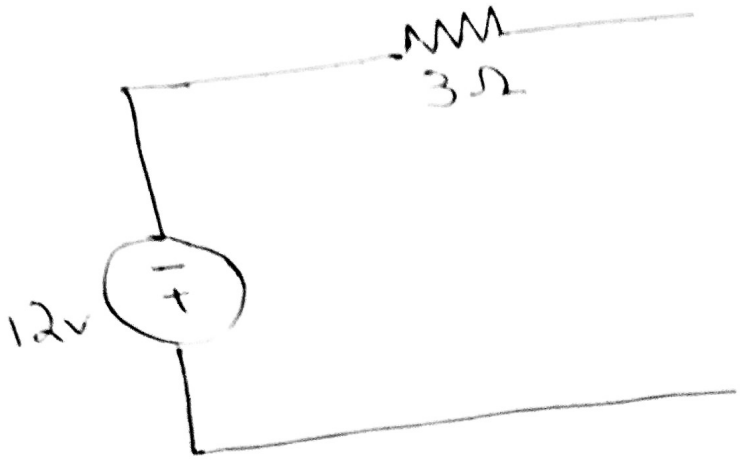

Solⁿ:- $I = \frac{V}{R} = \frac{12}{3} = 4A$

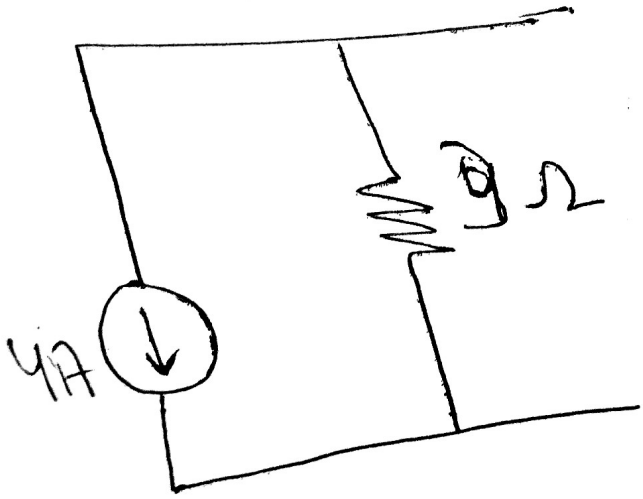

Combination of Sources:-

①:- Voltage Sources in Series:-

case 1:-

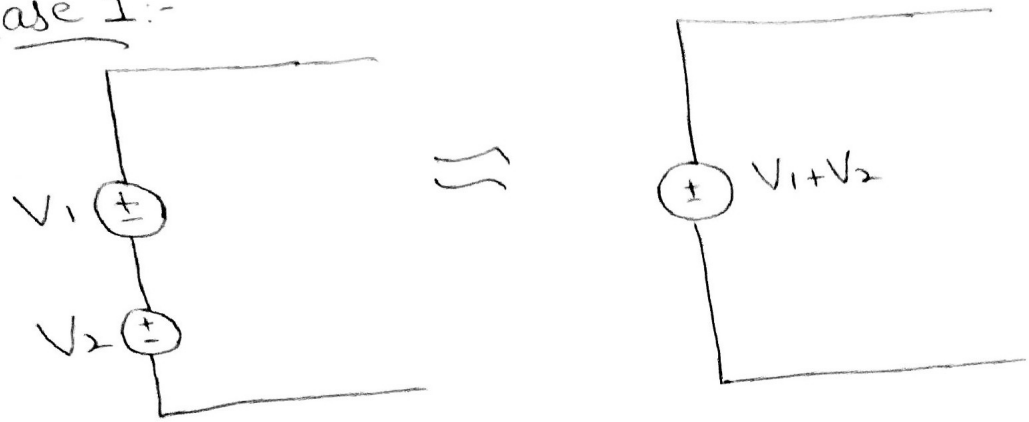

case 2:-

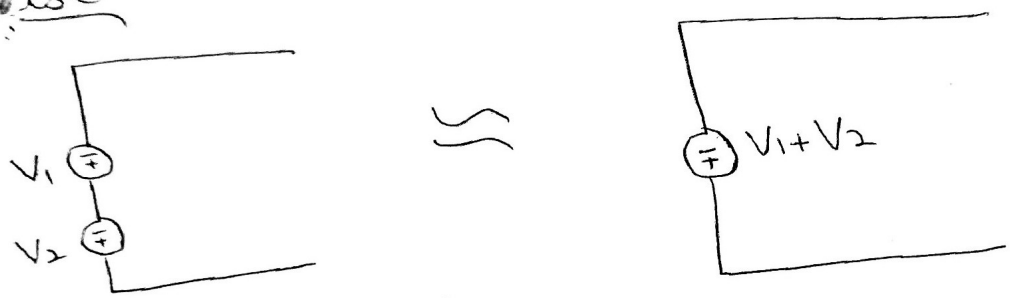

case 3:-

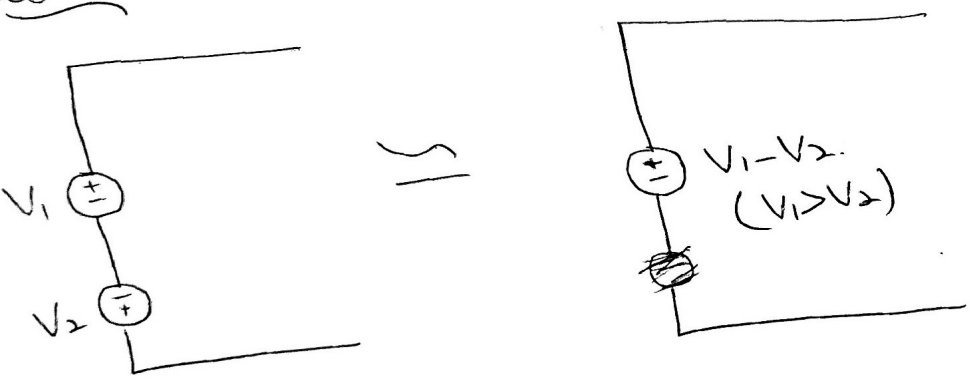

case 4:-

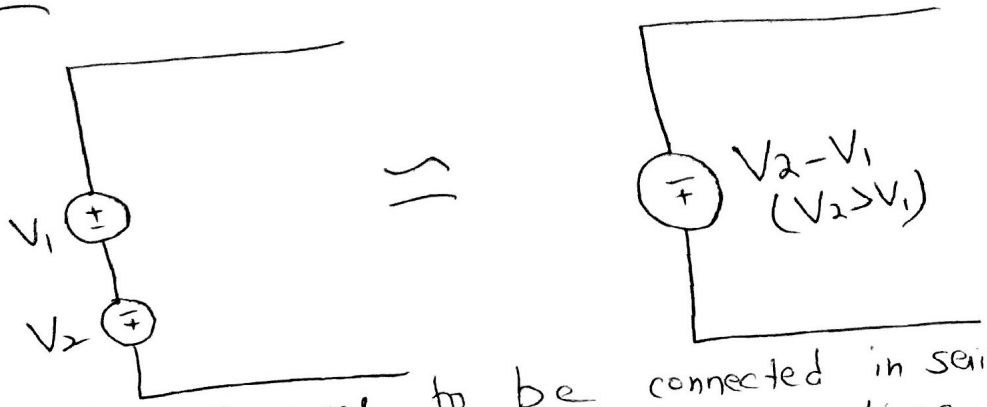

The voltage sources to be connected in series must have same current ratings though their voltage ratings may be same or different.

2):- Voltage Sources in Parallel:-

case 1:-

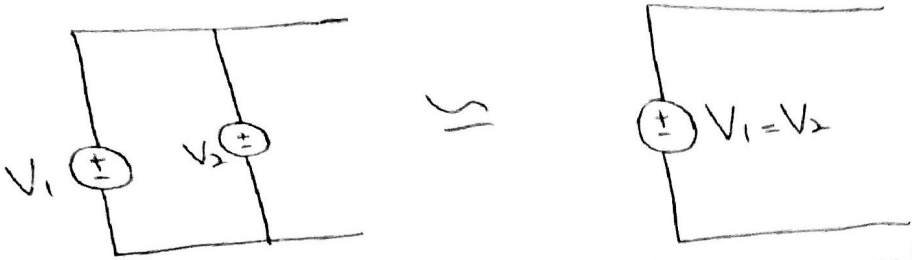

Hence the voltage sources to be connected in parallel must have same polarity and voltage ratings though their current rating may be same or different.

3):-

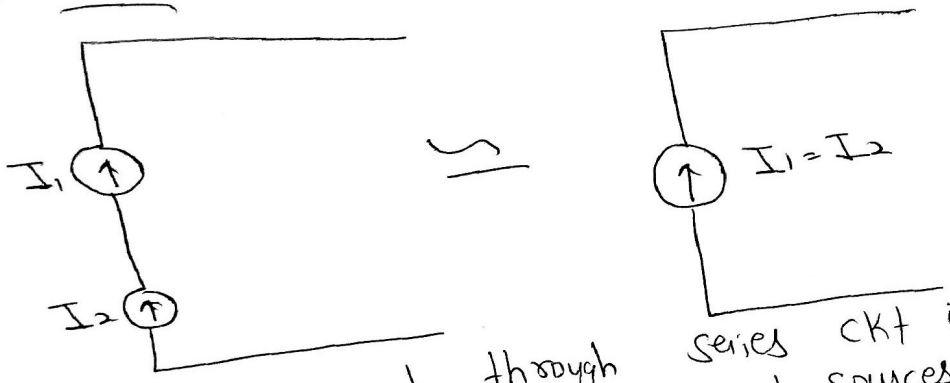

current Sources in Series:-

Hence the current through series ckt is always same hence it must be noted that the current sources to be connected in series must have same current ratings though their voltage ratings may be same or different.

4):- current Sources in parallel:-

case 1:-

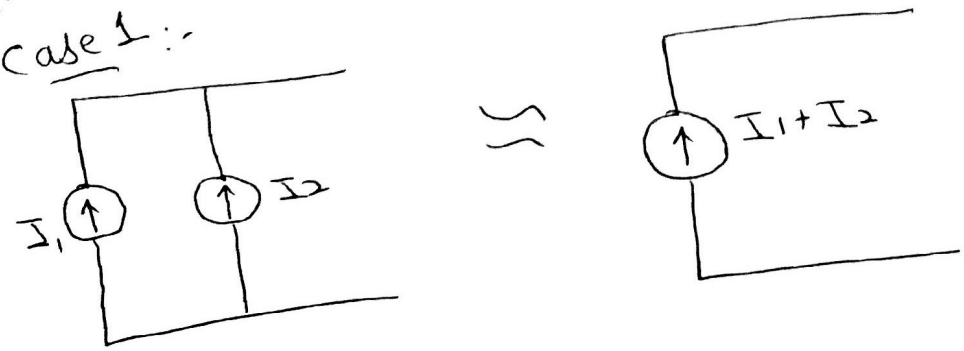

Case 2 :-

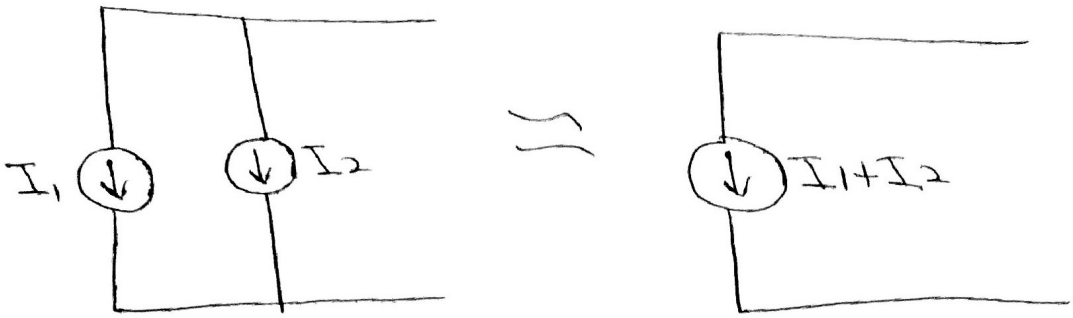

Case 3:-

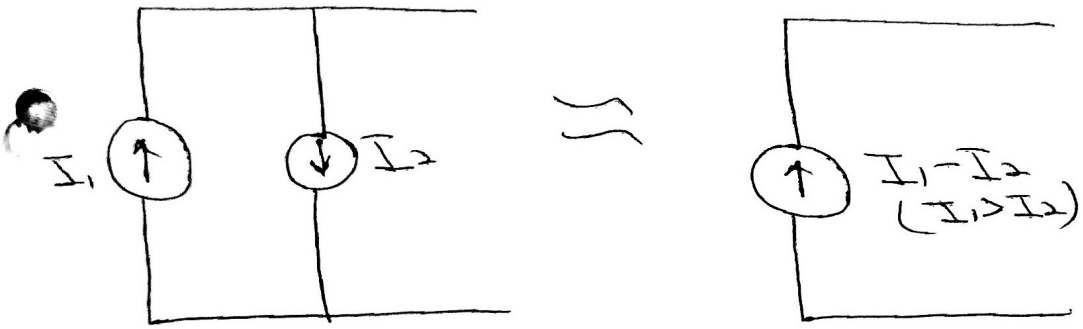

Case 4:-

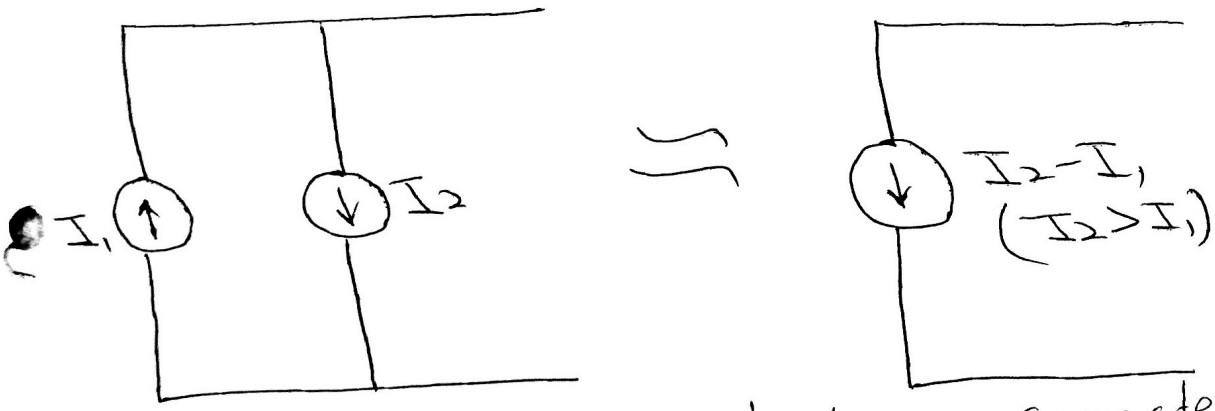

The current sources to be connected in parallel must have same voltage ratings though their current ratings may be same or different.

Numerical:-

Consider the circuit shown below. Find the current through the central 5Ω resistor by source conversion.

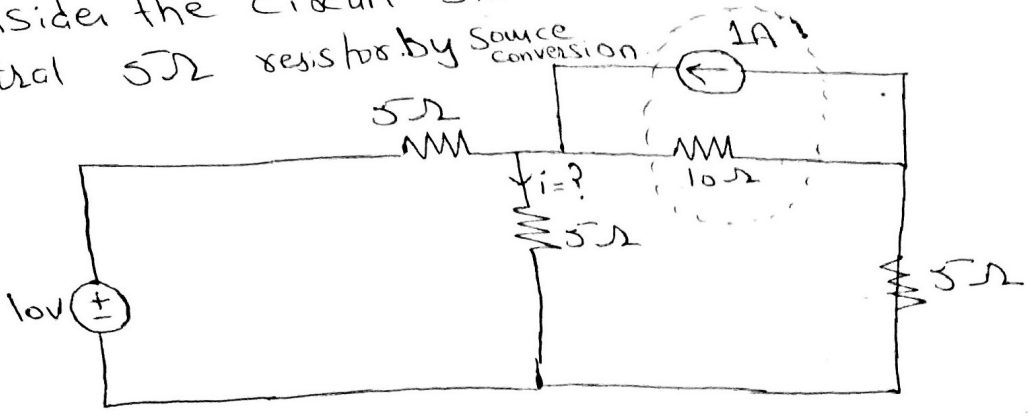

Sol^n:-

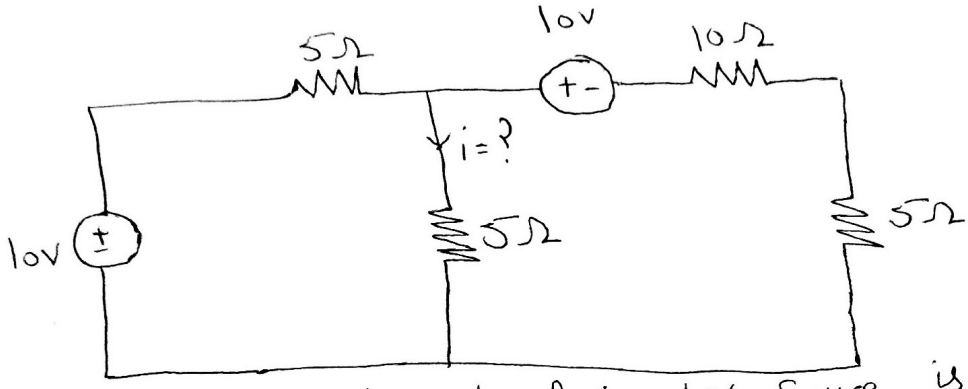

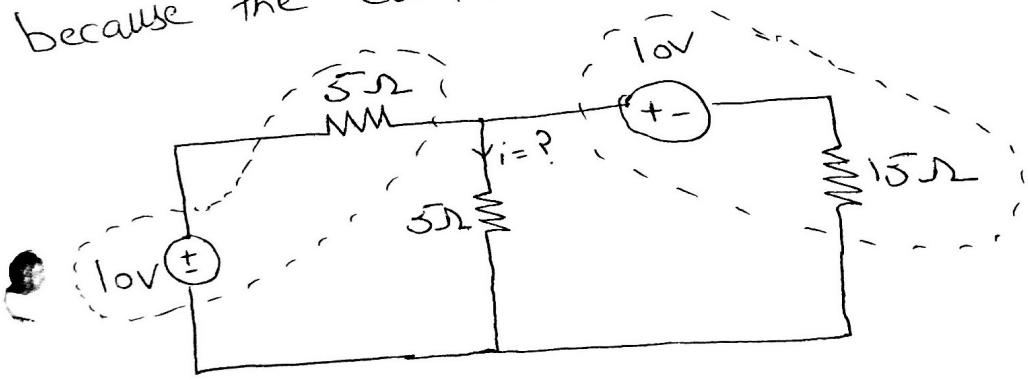

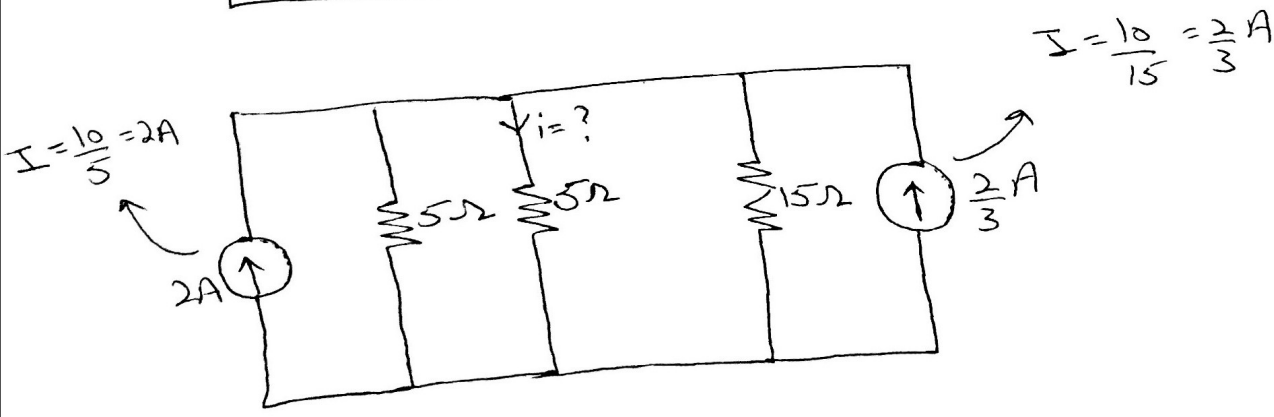

Note that the +ve terminal of the 10V source is placed to the left because the current source arrow was pointing to the left.

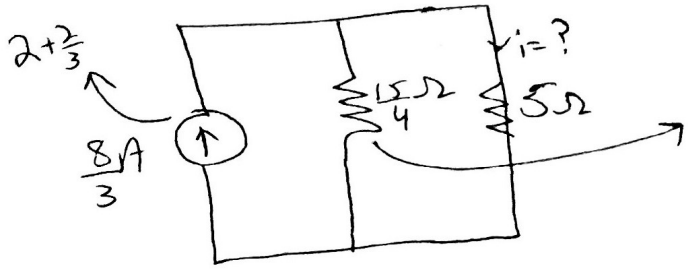

$$\frac{1}{R_{eq}} = \frac{1}{5} + \frac{1}{15} = \frac{3+1}{15} = \frac{4}{15}$$

$$R_{eq} = \frac{15}{4}\Omega$$

$\frac{8}{3} \times \frac{15}{4} = 10V$

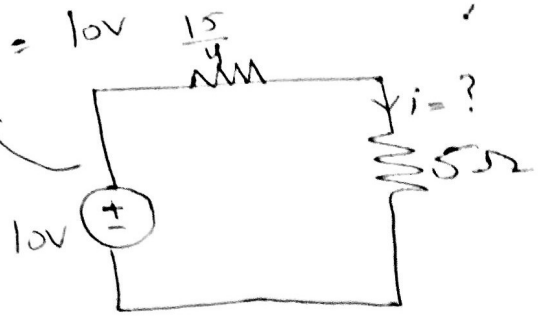

=

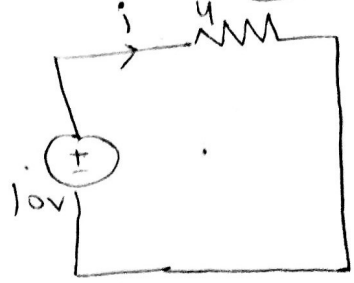

$\frac{15}{4} + 5 = \frac{15+20}{4}$

$$i = \frac{10}{\frac{35}{4}} = \frac{10 \times 4}{35} = \boxed{\frac{8}{7} A}$$

Q:- Find the current in 6KΩ resistor in the below figure by converting the current source to a voltage source. ①

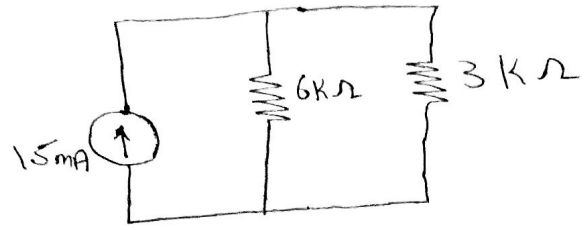

Sol^n:- $V = 15m \times 6K = 45V$

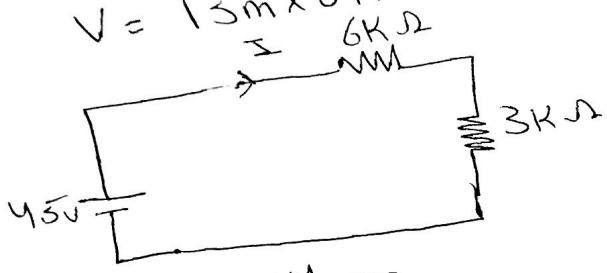

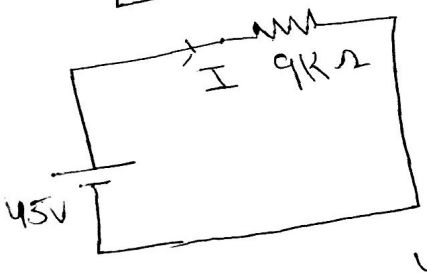

$$I = \frac{V}{R} = \frac{45}{9\times10^3} = \boxed{5mA}$$

Q2:-

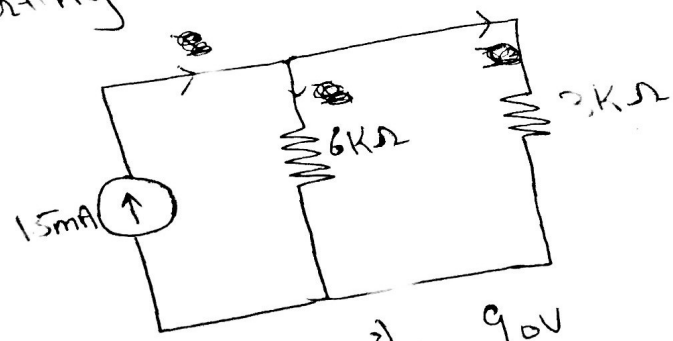

Find the current in the 3KΩ resistor in below fig by converting the current source to voltage source.

$V = (15\times10^{-3})(6\times10^3) = 90V$

Sol^n:-

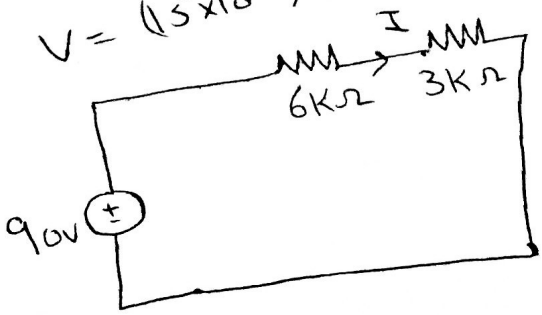

$\Rightarrow$

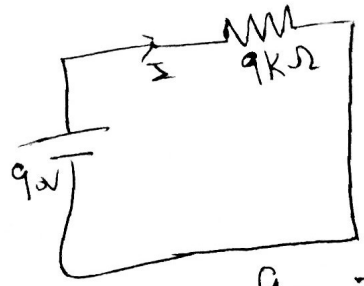

$$I = \frac{90}{9\times10^3} = \boxed{10mA}$$