Assignment (2) Page (1)

Name Riaz Ahmad.

ID 15419

Degree BS (SE)

Teacher Sir. M. Amin

Assignment DLD.

Q1). The input waveform in figure is applied to a system of two inverters connected in series. draw the output waveform across each inverters in proper rotation to the input

Sol

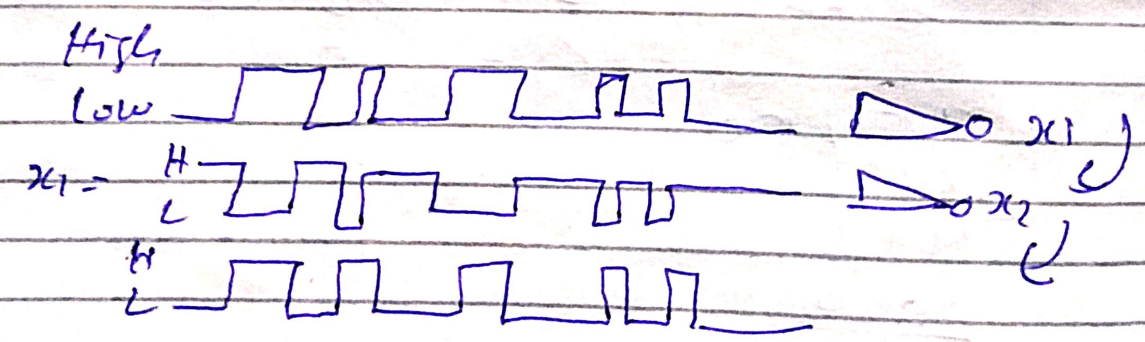

Q2).

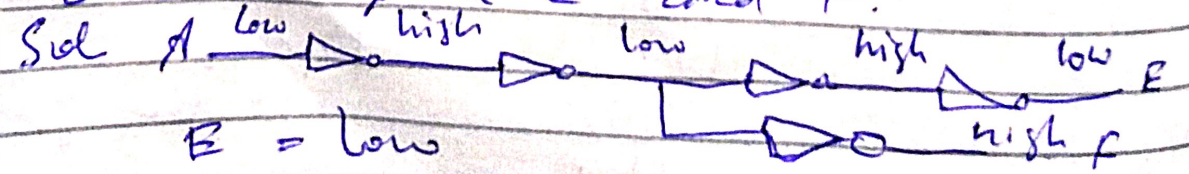

A combination of inverters is shown in figure if a low is applied to the point A determine the out at point E and F.

Sol

E = low

F = high

03) If waveform is Q.1 is applied to figure in Q.2 at point A. Determine the waveform from point B to f.
Solution:

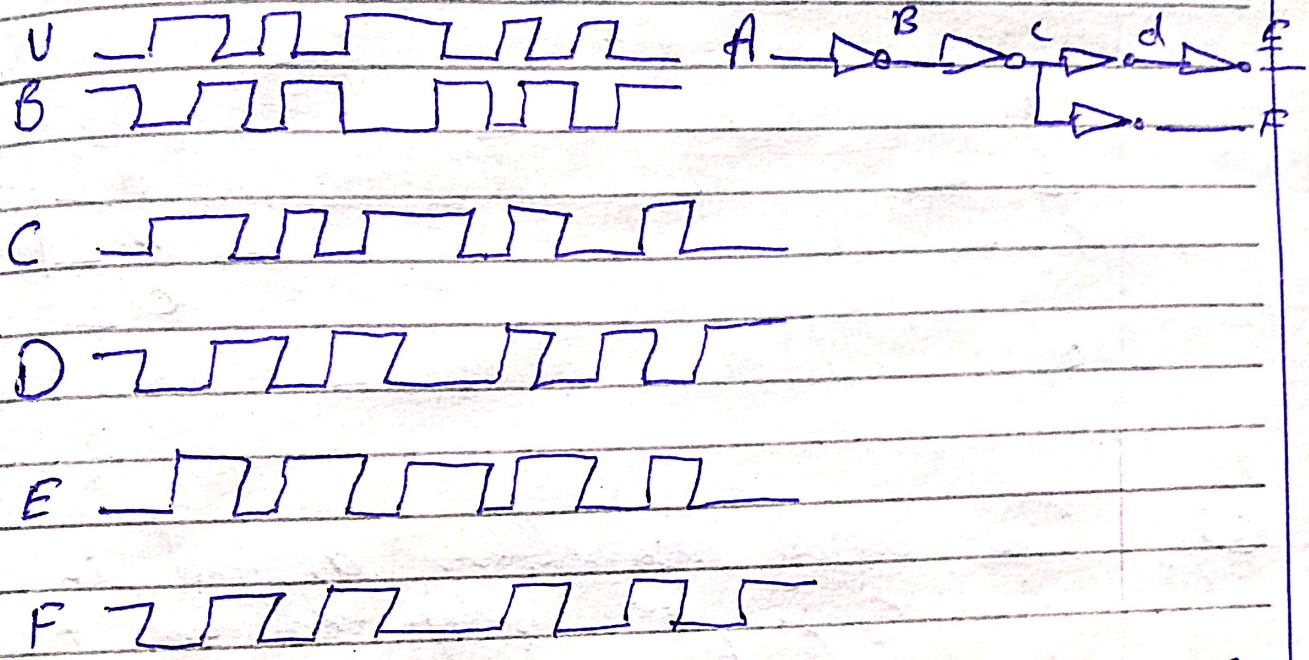

04) Determine the output x for 2 input And gate with the input waveform
Sol

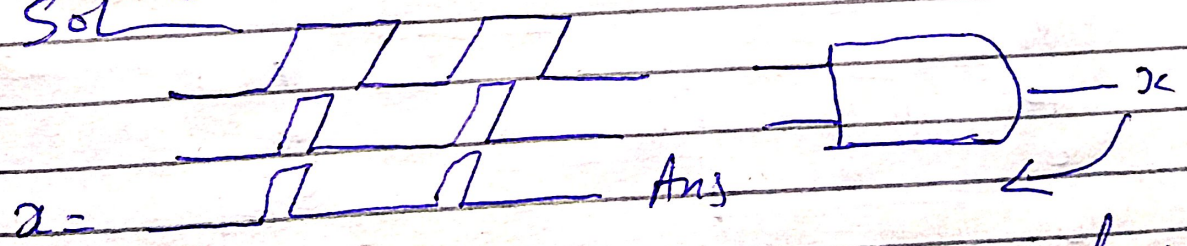

05)

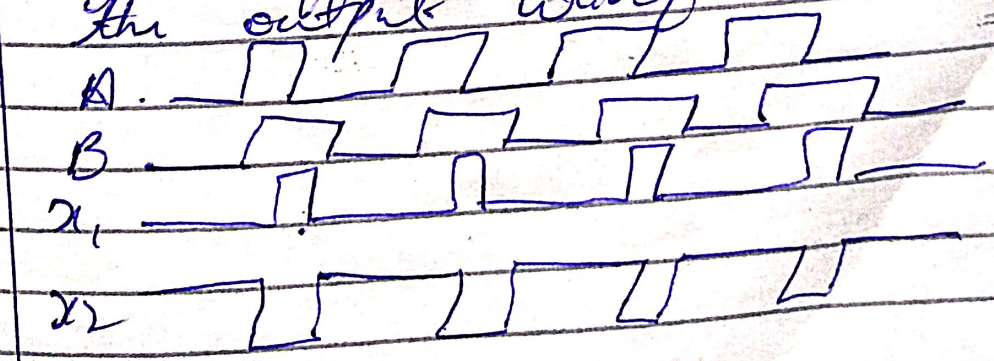

The wave in figure are applied to point A & B at a 2-input and gate followed by inverter. Draw the output waveform.

(b)

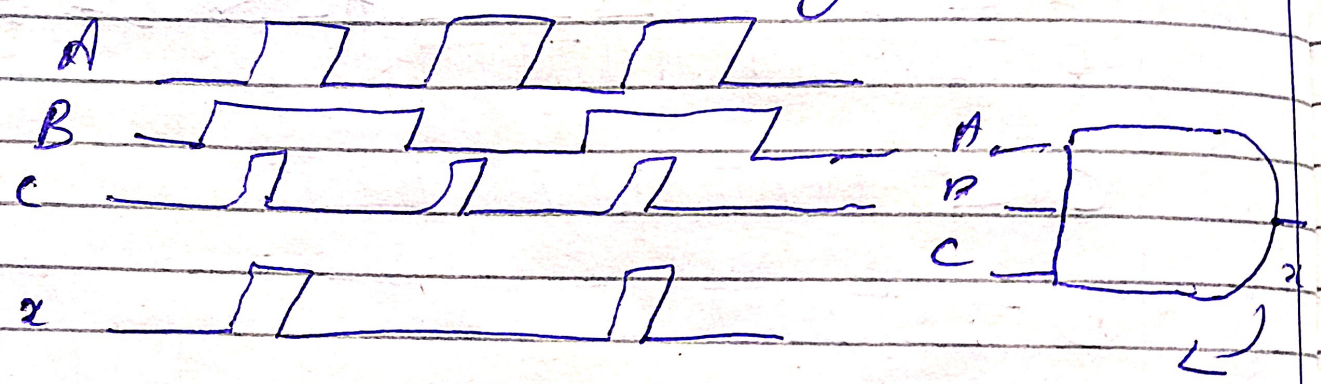

. The input waveform applied to 3 input and gate are as indicated in figure show the output waveform in proper direction relation to input with a timing diagram.

(07).

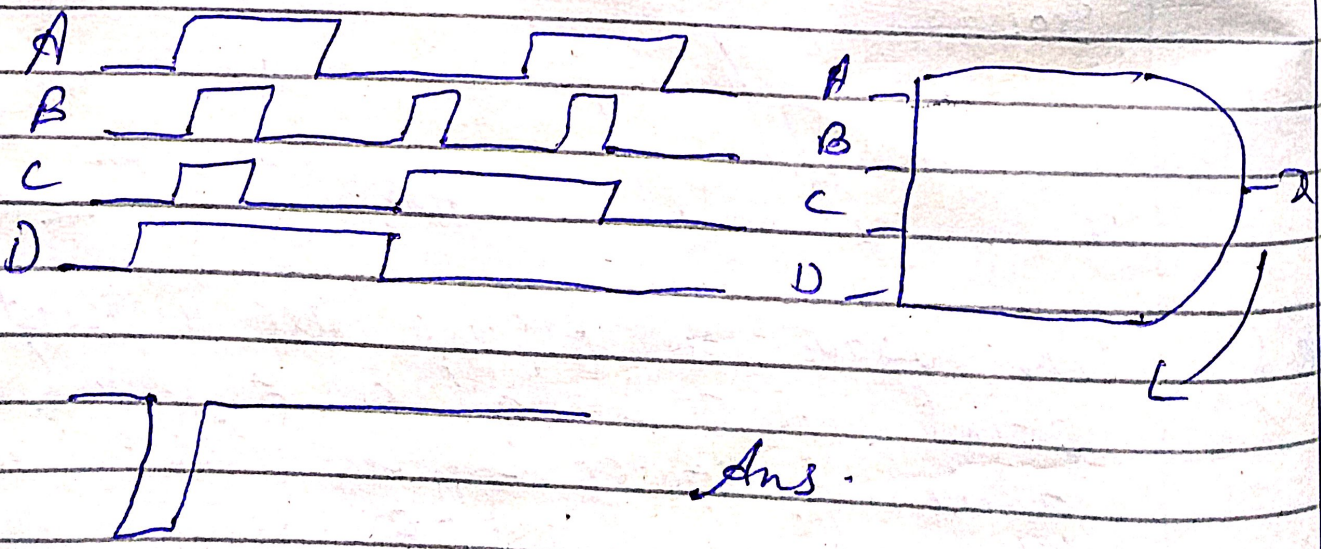

The input waveform applied to 4 input And gate as indicated in figure the output is fed to inverter. Draw the net output waveform of this System.

Ans.

08).

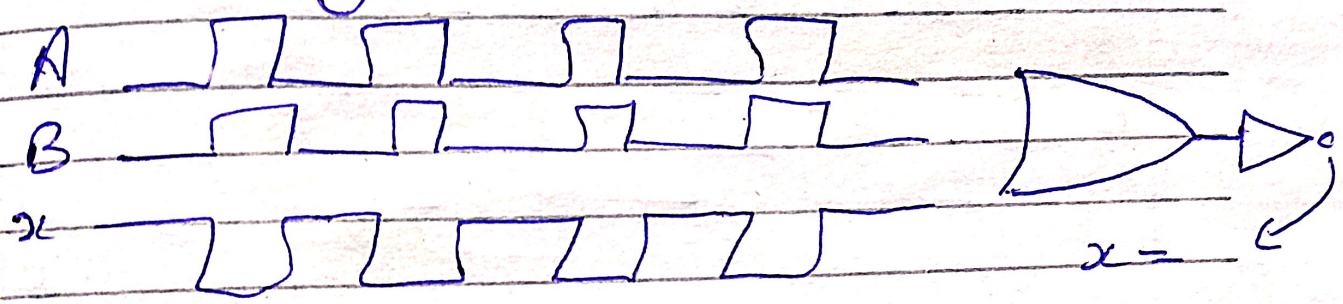

Determine the output for a two input OR gate when the input waveforms are as in figure 04 and draw a timing diagram.

09).

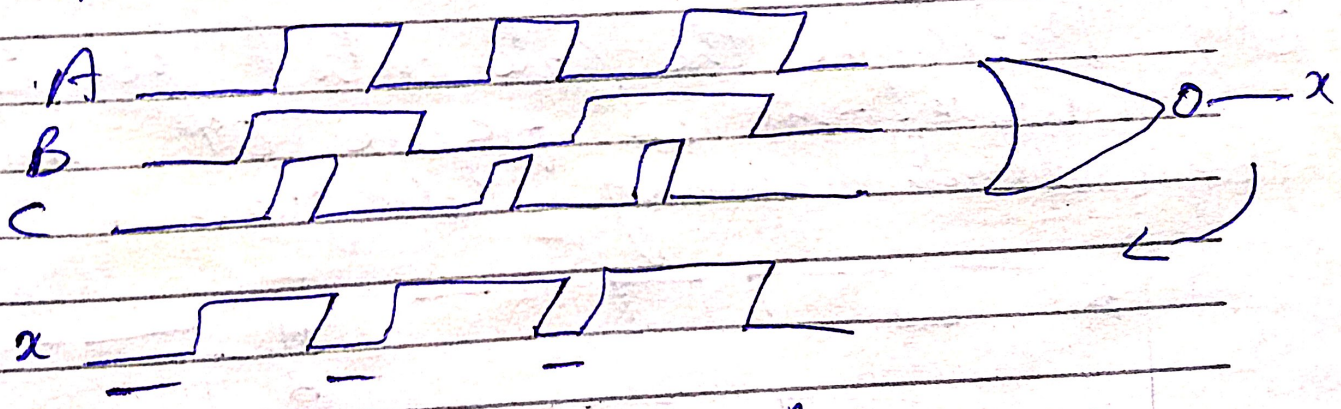

Repeat Q.6 for 3 input OR gate

Ans

(010).

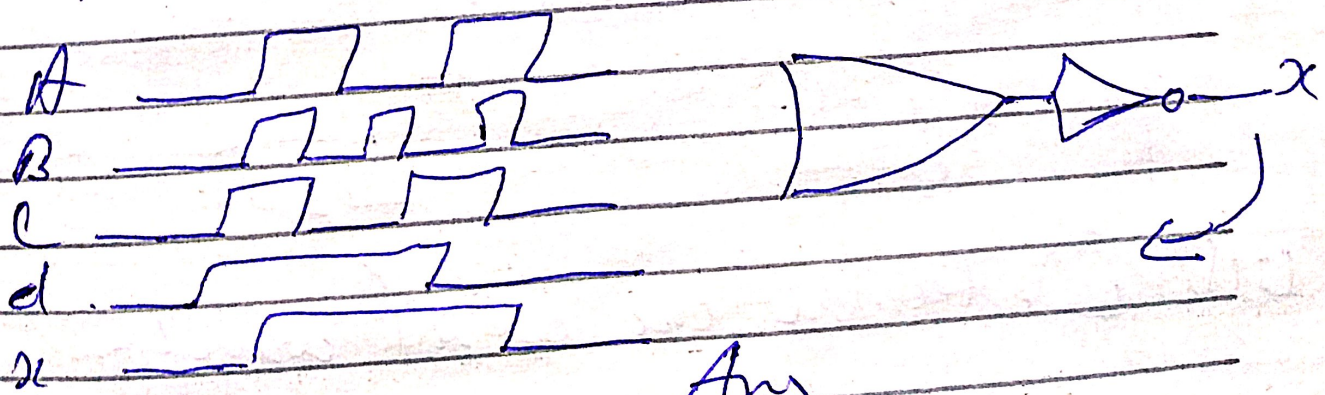

Repeat Q.7. for 4 input OR gate

Ans

Q13

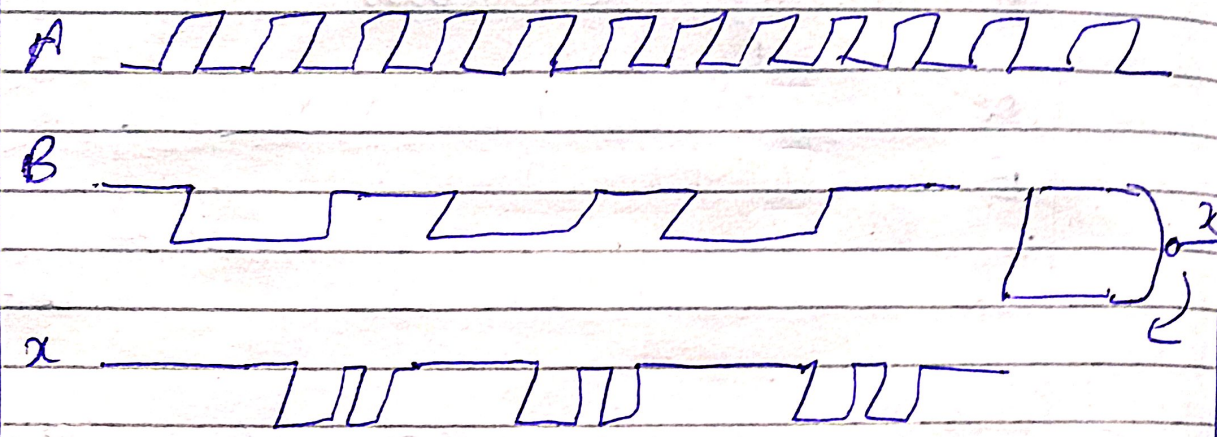

/ For the set of input waveforms Determine the output for the gate Show in Timing diagram.

Q14

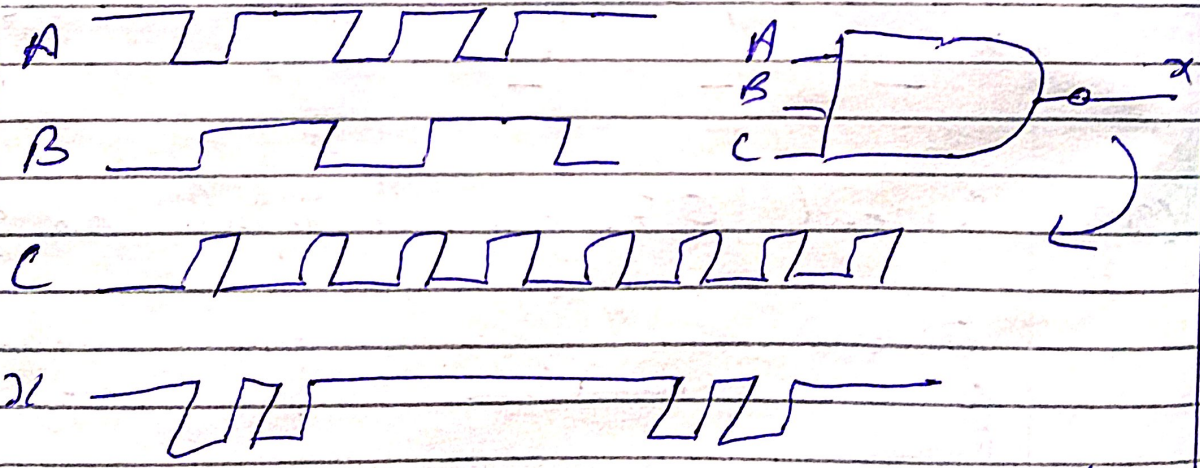

/ Determine the gate output for the input waveforms in figure Q4 and draw timing diagram.

Q15

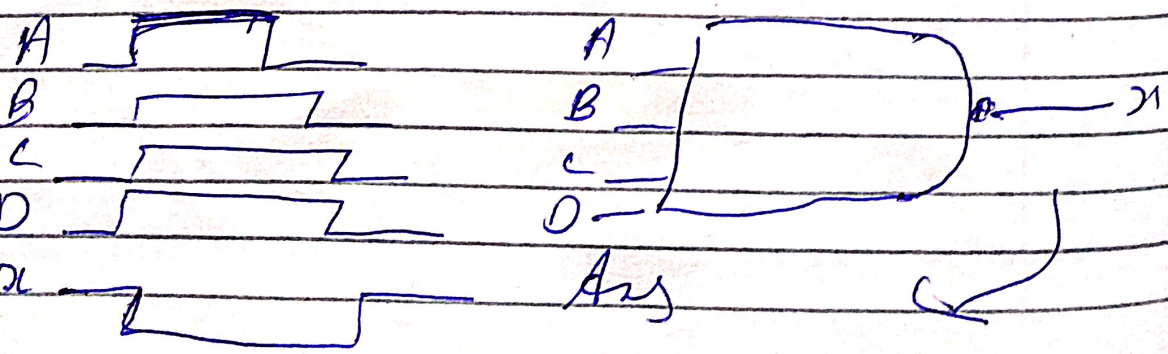

/ Determine the output waveform in figure Q10

Ans

Q16

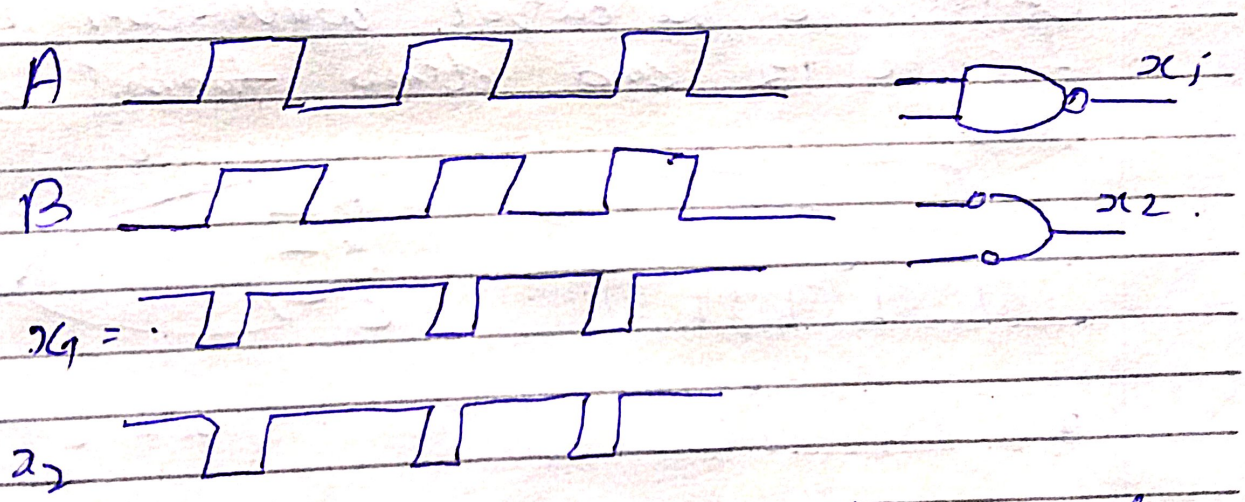

The two logic gates symbols shown in figure. It represents equivalent operation. The difference between the two is strictly from a functional viewpoint. For the NAD symbol. Look for two highs on the inputs to give low output. For the negative-or. Look at least one low on the input to give a high on the output

Ans

Q17

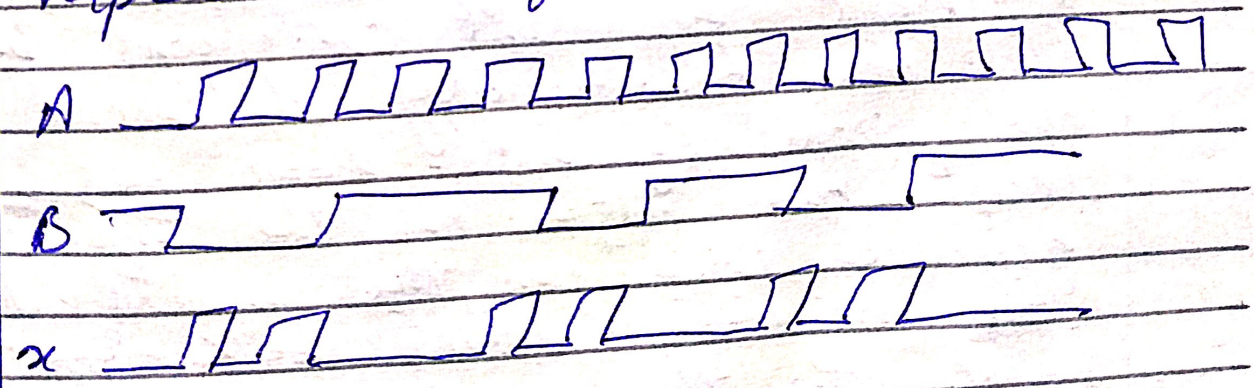

/ Repeat Q13 for 2 input NOR-gate.

Q18).

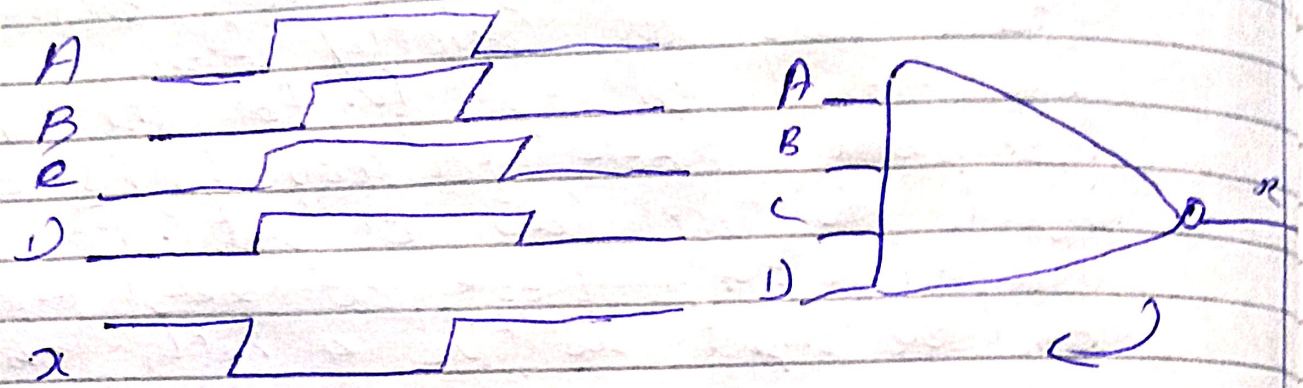

Repeat Q15 for four input NOR gate.

Q19).

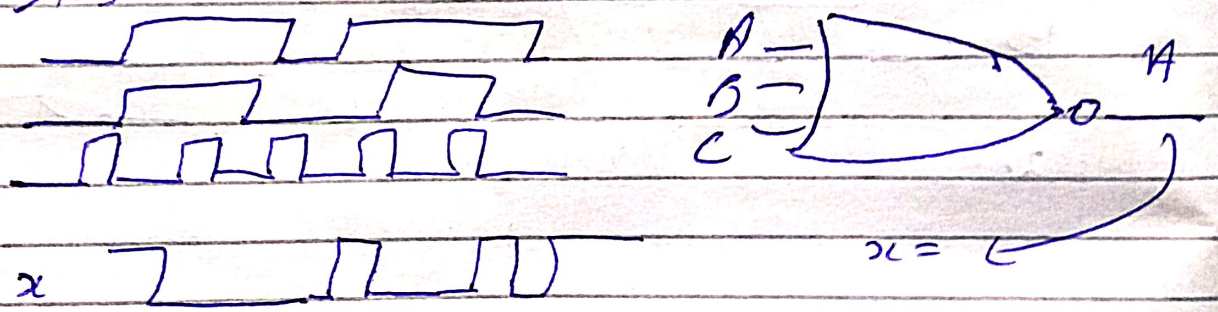

Determine the output waveform in figure 12 and draw timing diagram.
Ans.

Q20) The NOR and negative-AND symbols represent equivalent operations but they are functionally different for the NOR symbol: look for at least one high on the inputs to give a low on the inputs. For the negative-AND look for two lows on the inputs to give high output. Using these two functionally points of view. Show that both gates in figure 12 will produce the same output

Q0 Ans

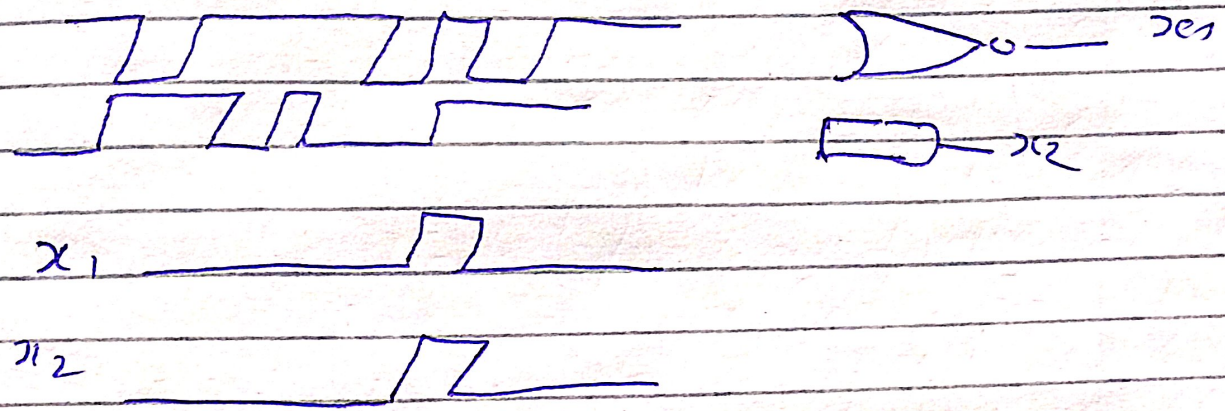

Q21.

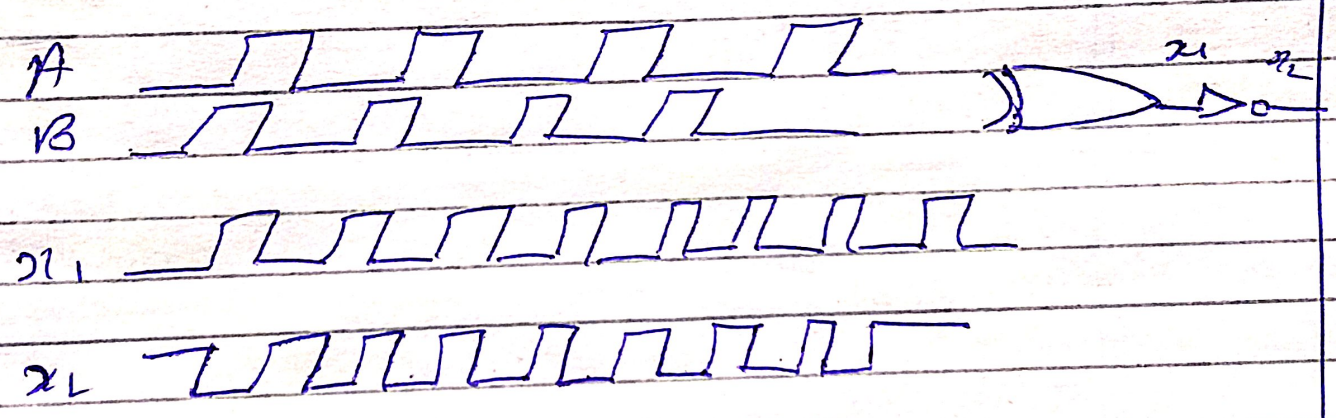

Repeat Q5 for an Exclusive OR gate
Ans.

Q22

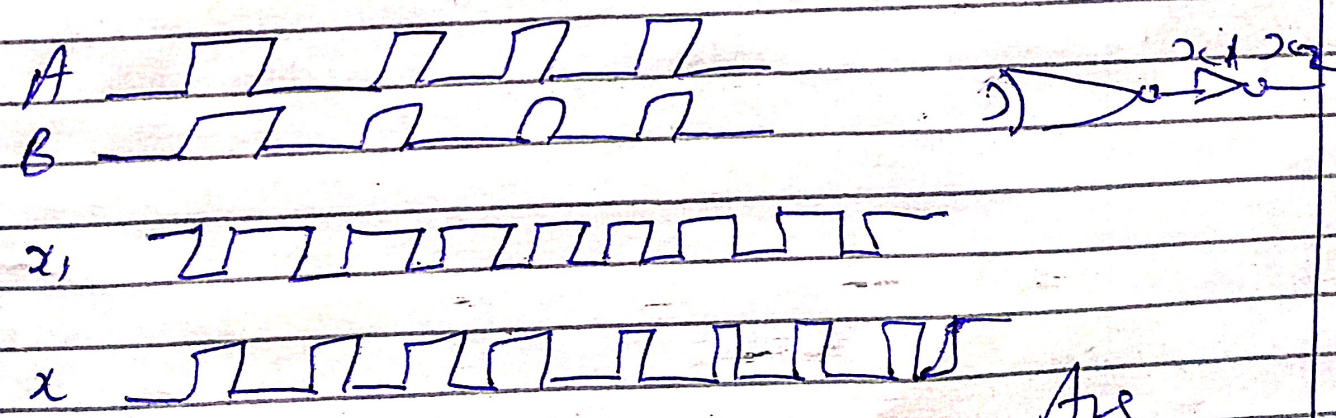

Repeat Q5 for an Exclusive NOR gate

Ans