DIGITAL LOGIC DESIGN

Assignment 4
Sir. Muhammad Amin

HASSAN MEHDI

15453
Csc-201

Ans Q 1:

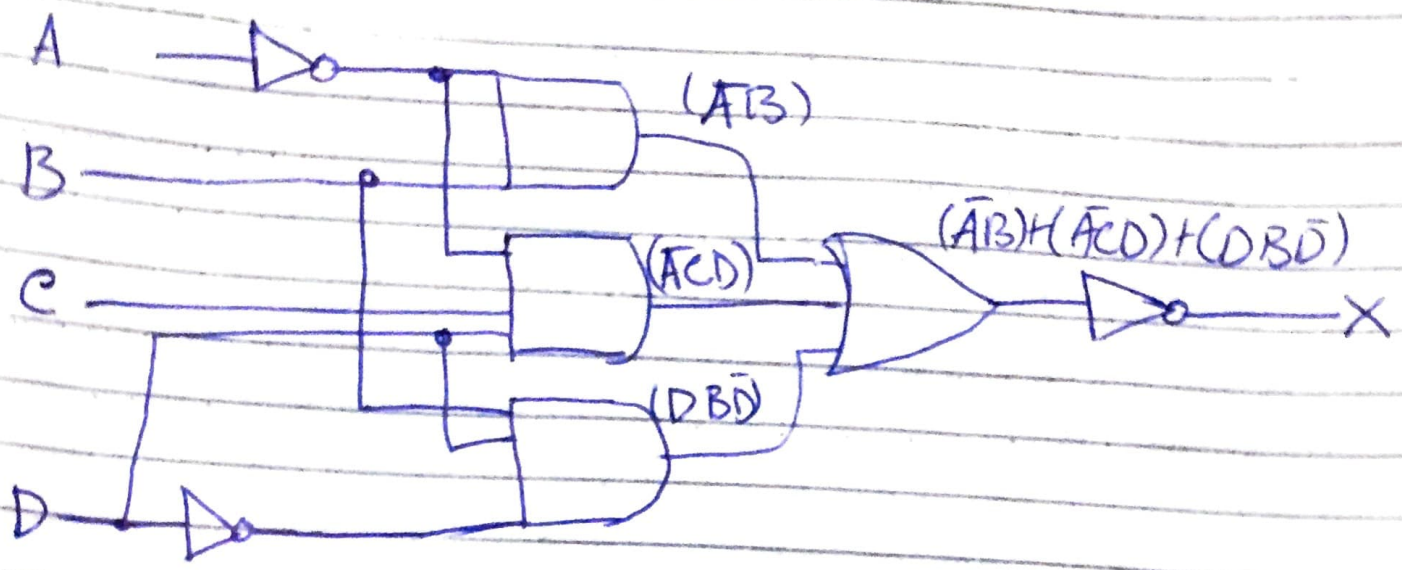

$$X = \overline{(AB)+(\bar{A}CD)+(DB\bar{D})}$$

Ans

Ans Q 2:

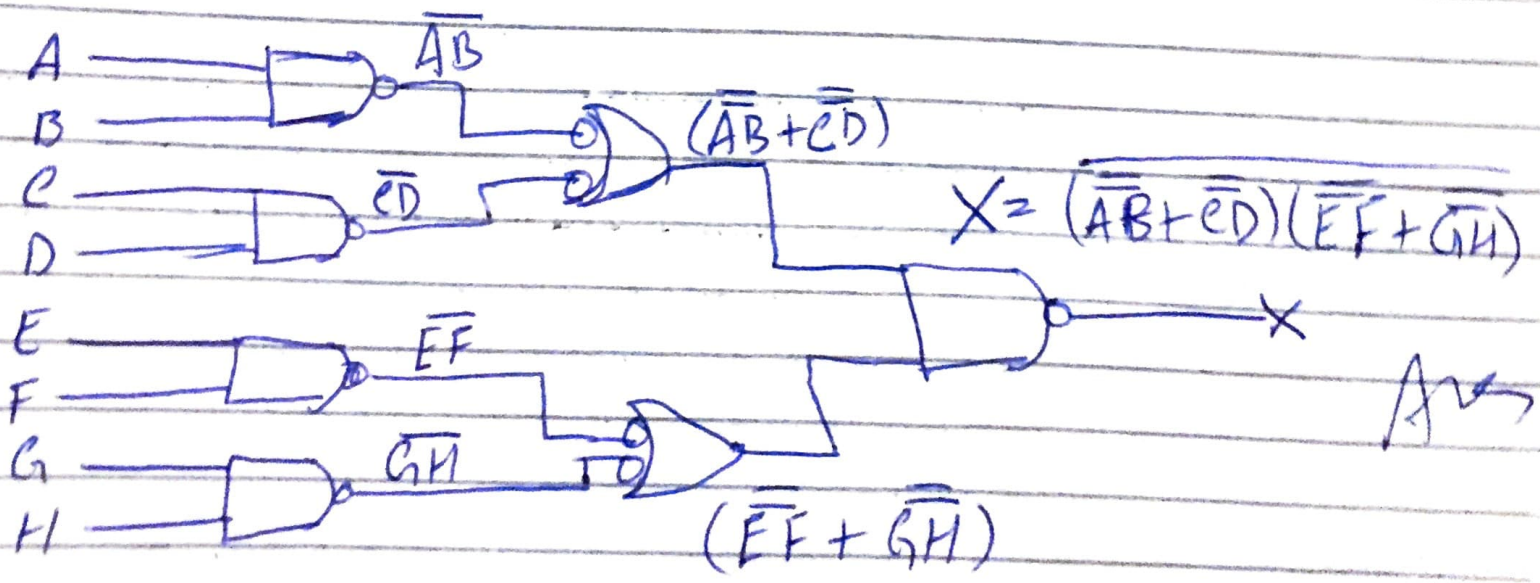

Ans

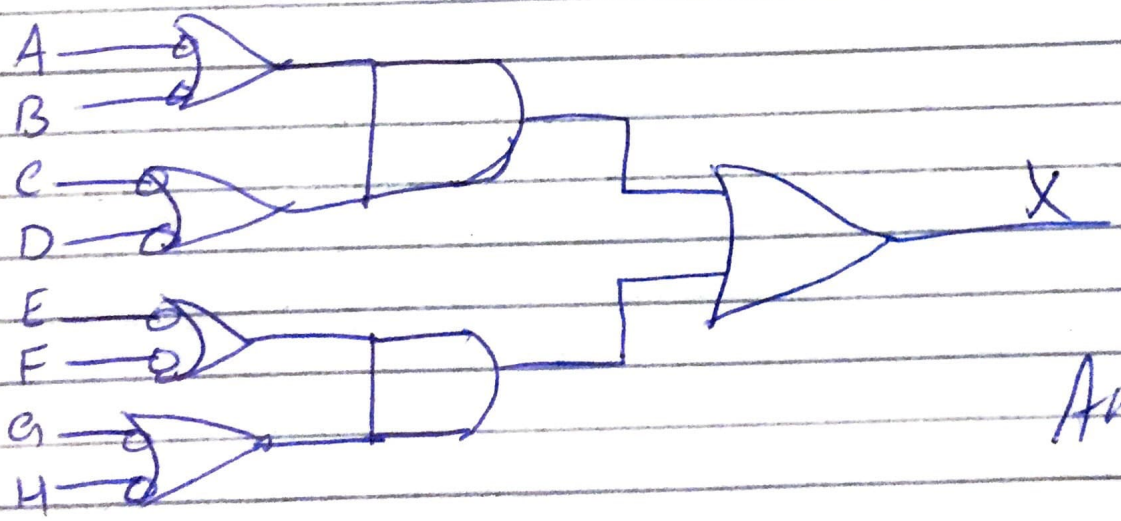

using De-morgan's Law to Convert the given Expression into And-OR equivalent.

$$= \overline{(\overline{AB}+\overline{CD})(\overline{EF}+\overline{GH})}$$

$$\overline{(AB+CD)(EF+GH)} \Rightarrow \bar{\bar{A}} = A$$

$$\overline{(AB+CD)}+\overline{(EF+GH)} \qquad \overline{AB} = \bar{A}+\bar{B}$$

$$(\bar{A}\bar{B}\bar{C}\bar{D})+(\bar{E}\bar{F}\bar{G}\bar{H}) \qquad \overline{A+B} = \bar{A}\bar{B}$$

$$(\bar{A}+\bar{B})(\bar{C}+\bar{D})+(\bar{E}+\bar{F})(\bar{G}+\bar{H}) \qquad \overline{AB} = \bar{A}+\bar{B}$$

Ans

~~Ans Q 3:~~

Ans Q 4:

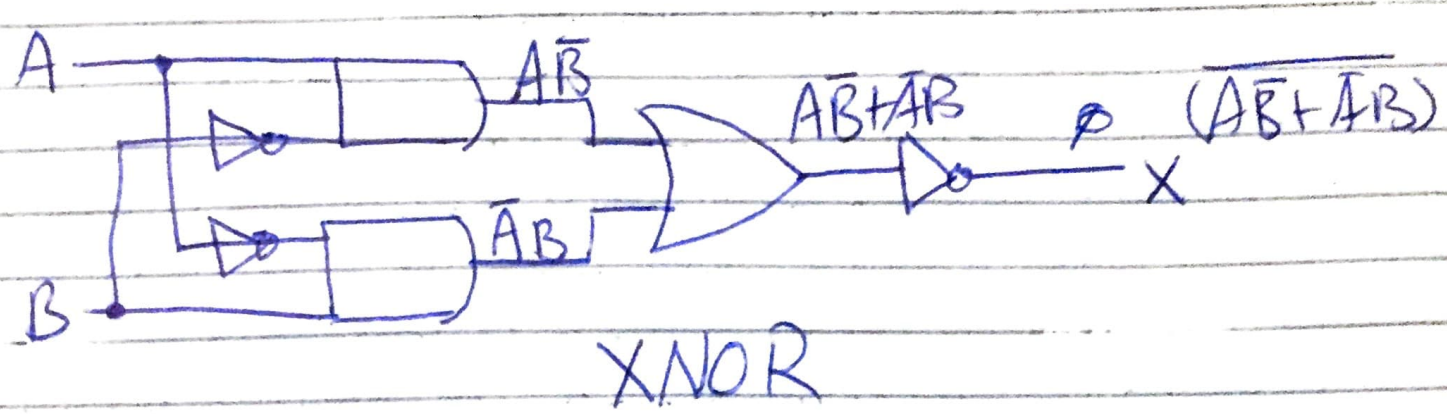

$X = \overline{(A\bar{B} + \bar{A}B)}$ Ans

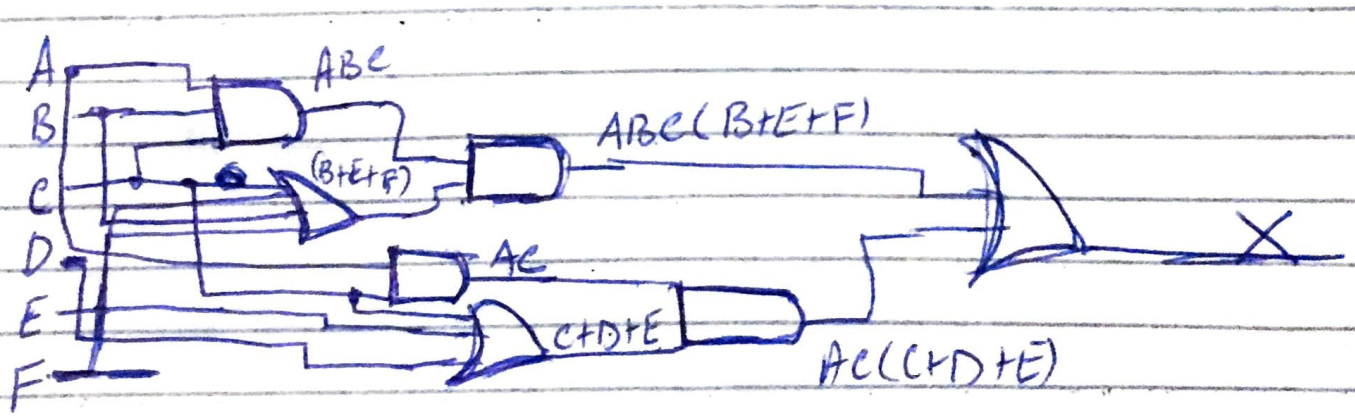

Ans Q 5:

$X = ABC(B+E+F) + AC(C+D+E)$

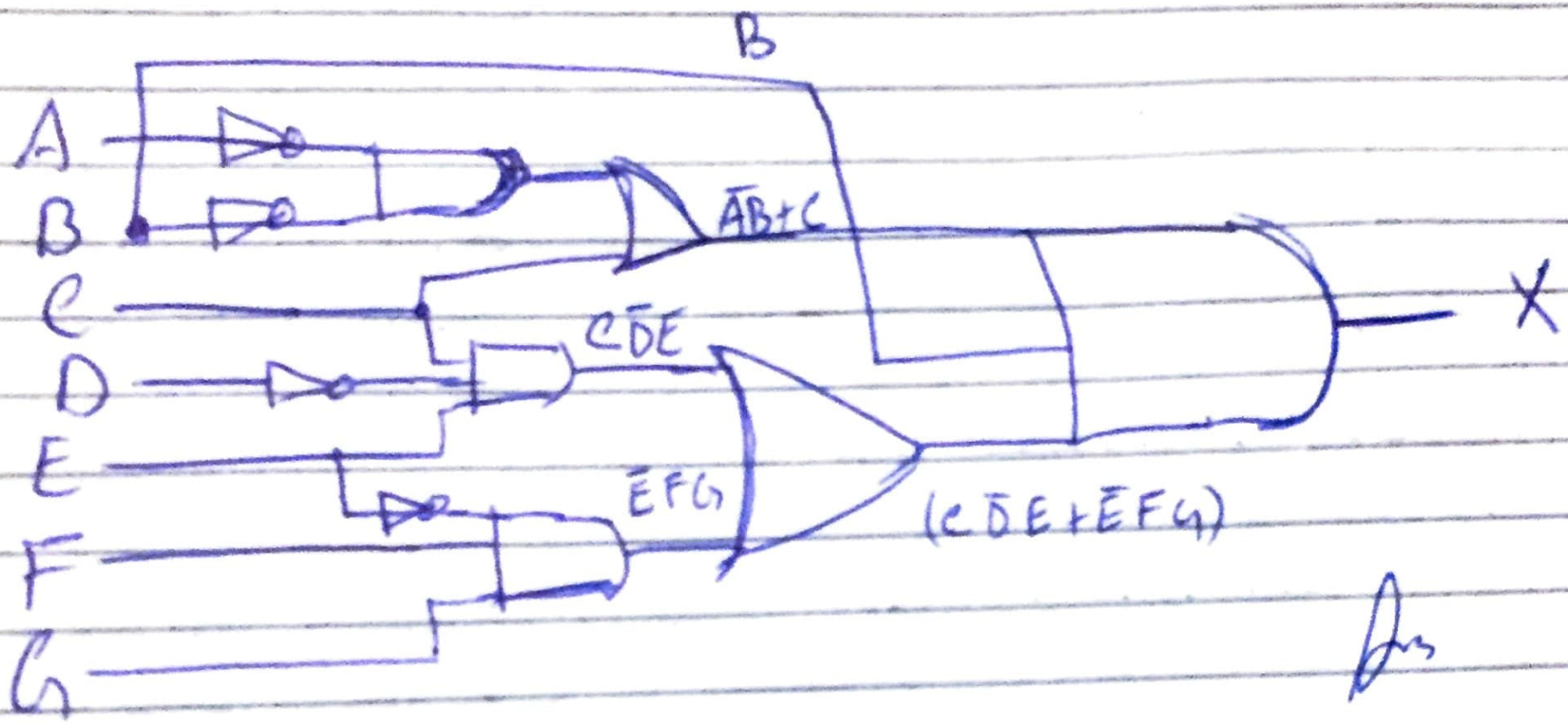

Ans Q 6:

$$X = B[(C\bar{D}E) + (\bar{E}FG)](\bar{A}B + C)$$

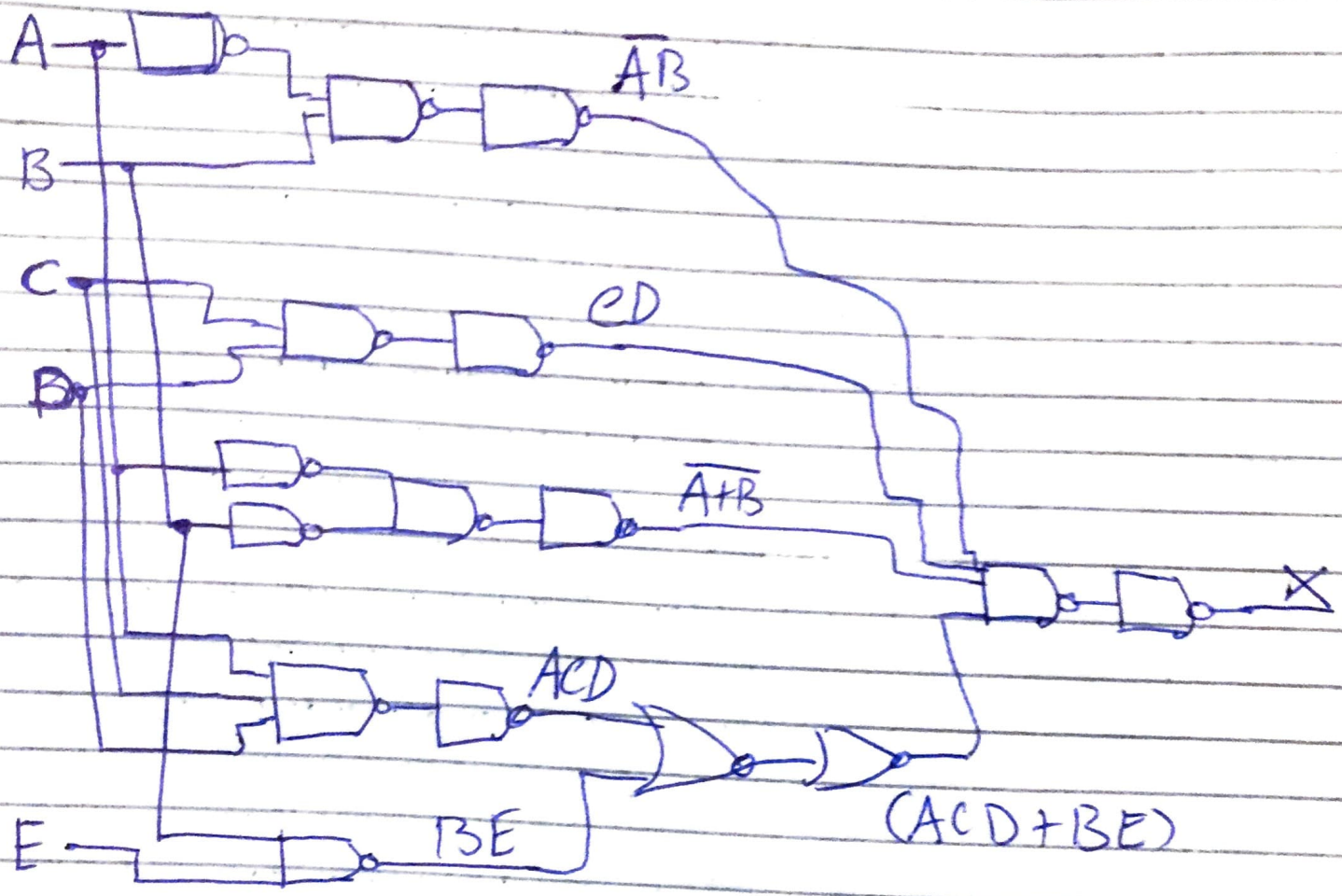

Ans Q 7:

$$X = \bar{A}B + CD + \cancel{\bar{A}B}(\overline{A+B})(ACD + \overline{B}E)$$

$X = \bar{A}B + CD + (\overline{A+B})(ACD + BE)$

Ans Q 8:

$X = (\bar{A}\bar{B}C\bar{D}) + (\bar{A}\bar{B}CD) + (\bar{A}B\bar{C}\bar{D}) + (A\bar{B}\bar{C}\bar{D}) + (\bar{A}\bar{B}\bar{C}D) + (A\bar{B}C\bar{D}) +$
$(A\bar{B}CD) + (ABCD)$

Ans Q 9:

$$\overline{X = [\overline{AB}(\overline{B+C})] + C}$$

By simplifying X, we get

$$AB + C$$

~~A B C AB $\overline{AB}$ $(\overline{B+C})$ $\overline{C}$~~

A	B	C	AB	$\overline{AB}$	$\overline{B+C}$	$\overline{C}$	AB+C	$\overline{AB} \cdot \overline{B+C}$	$\overline{\overline{AB}(\overline{B+C})+C}$
0	0	0	0	1	1	1	0	1	0
0	0	1	0	1	0	0	1	0	1
0	1	0	0	1	0	1	0	0	0
0	1	1	0	1	0	0	1	0	1
1	0	0	0	1	1	1	0	1	0
1	0	1	0	1	0	0	1	0	1
1	1	0	1	0	0	1	1	0	0
1	1	1	1	0	0	0	1	0	1

Ans Q 10:

$X = B[(C\bar{D}E) + (\bar{E}FG)](\bar{A}\bar{B} + C)$

$=$

$B(C\bar{D}E + \bar{E}FG)(\bar{A} + \bar{B} + C)$

$(BC\bar{D}E + B\bar{E}FG)(A + B + C)$

$\bar{A}BC\bar{D}E + \bar{A}B\bar{E}FG + \bar{B}BC\bar{D}E + \bar{B}B\bar{E}FG$

$+ BC\bar{D}E + BC\bar{E}FG$

$\bar{A}BC\bar{D}E + \bar{A}BEFG + 0(C\bar{D}E) + 0(\bar{E}FG)$
$+ BC\bar{D}E + BC\bar{E}FG$

$= \bar{A}BC\bar{D}E + \bar{A}BEFG + BC\bar{D}E + BC\bar{E}FG$

Ans

Ans Q 11:

$X = \bar{A}B + CD + (\overline{A+B})(ACD + B\bar{E})$

$\bar{A}B + CD + (\overline{A\bar{B}})(ACD + \overline{B} + \bar{E}$

$\bar{A}B + CD + \overline{A\bar{B}}ACD + \overline{B\bar{A}\bar{B}} + \bar{A}E\bar{B}$

$\bar{A}B + CD + 0(\bar{B}CD) + \bar{A}\bar{B} + \bar{A}\bar{B}\bar{E}$

$\bar{A}B + CD + \bar{A}\bar{B} + \bar{A}\bar{B}\bar{E}$ Ans

Ans Q 12:

$$X = \overline{(\overline{\overline{AB}+\overline{CD}})(\overline{\overline{EF}+\overline{GH}})}$$

Sol $\overline{(\overline{\overline{AB}+CD})(\overline{\overline{EF}+\overline{GH}})}$

$$= \overline{(AB+CD)(EF+GH)}$$

$$\overline{AB\overline{CD}+\overline{EF}\,\overline{GH}}$$

$$(\bar{A}+\bar{B})(\bar{C}+\bar{D})+(\bar{E}+\bar{F})(\bar{G}+\bar{H})$$

$$\bar{A}\bar{C}+\bar{A}\bar{D}+\bar{B}\bar{C}+\bar{B}\bar{D}+\bar{E}\bar{G}+\bar{E}\bar{H}+\bar{F}\bar{G}+\bar{F}\bar{H}$$

Ans

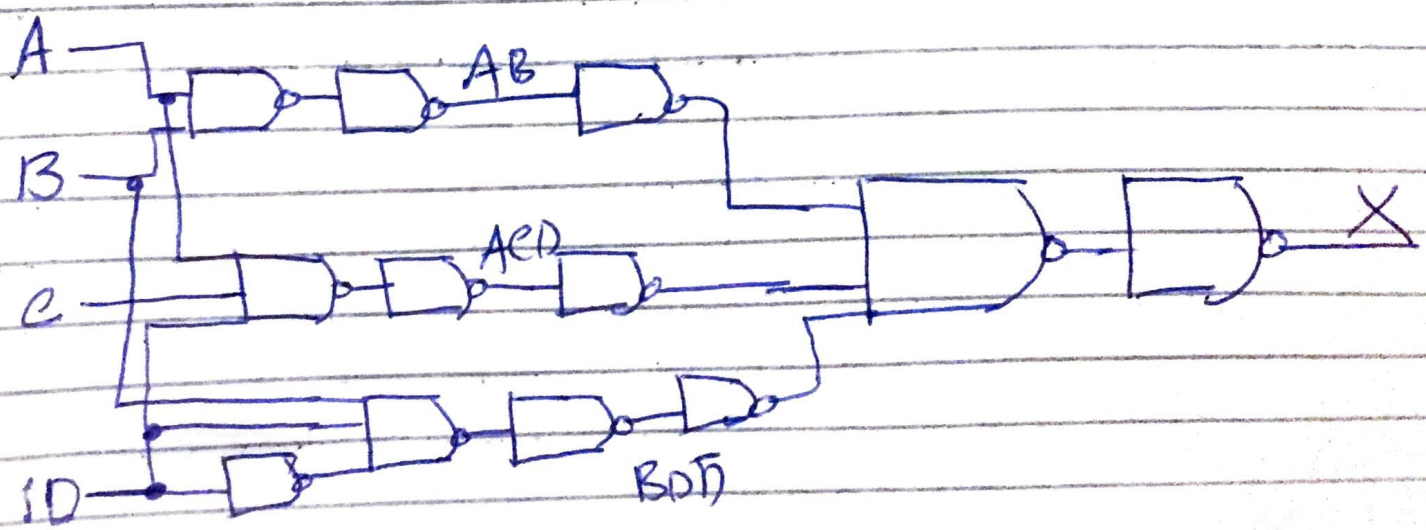

Ans Q 13:

$$X = \overline{AB+ACD+DB\bar{D}}$$

$$X = \overline{AB+ACD+DB\bar{D}}$$ Ans

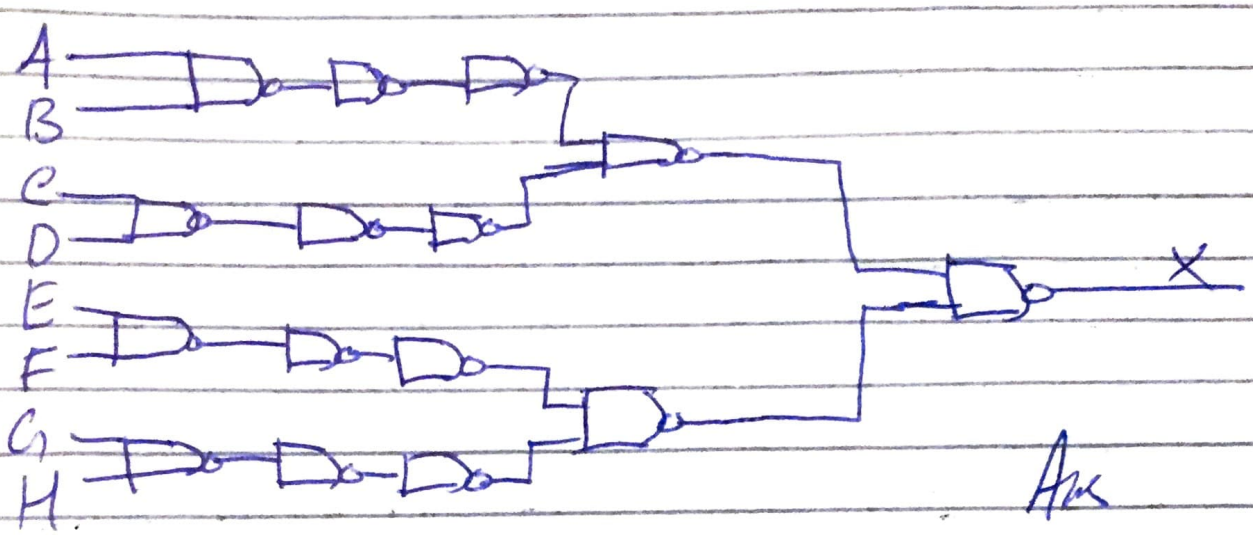

Ans Q 14:

$$X = \overline{(AB+CD)(EF+GH)}$$

Ans

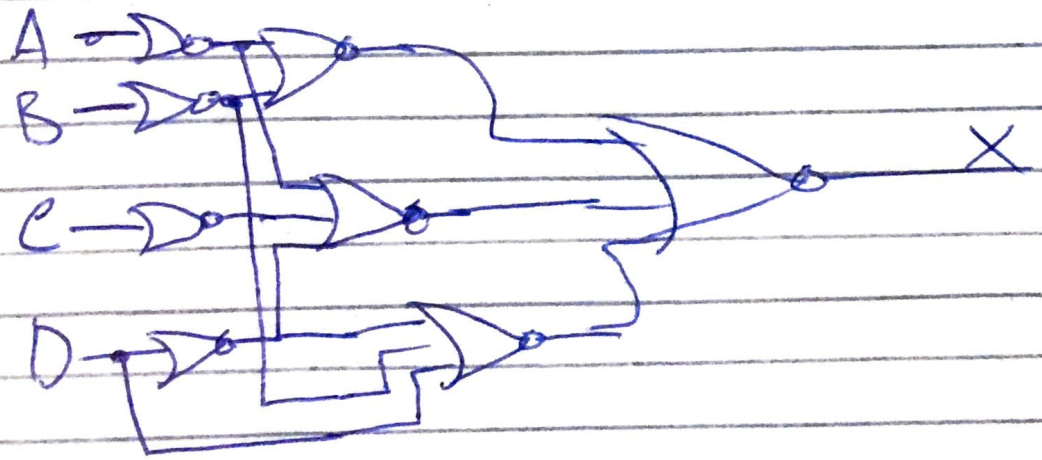

Ans Q 15:

$$X = \overline{AB + ACD + DB\bar{D}}$$

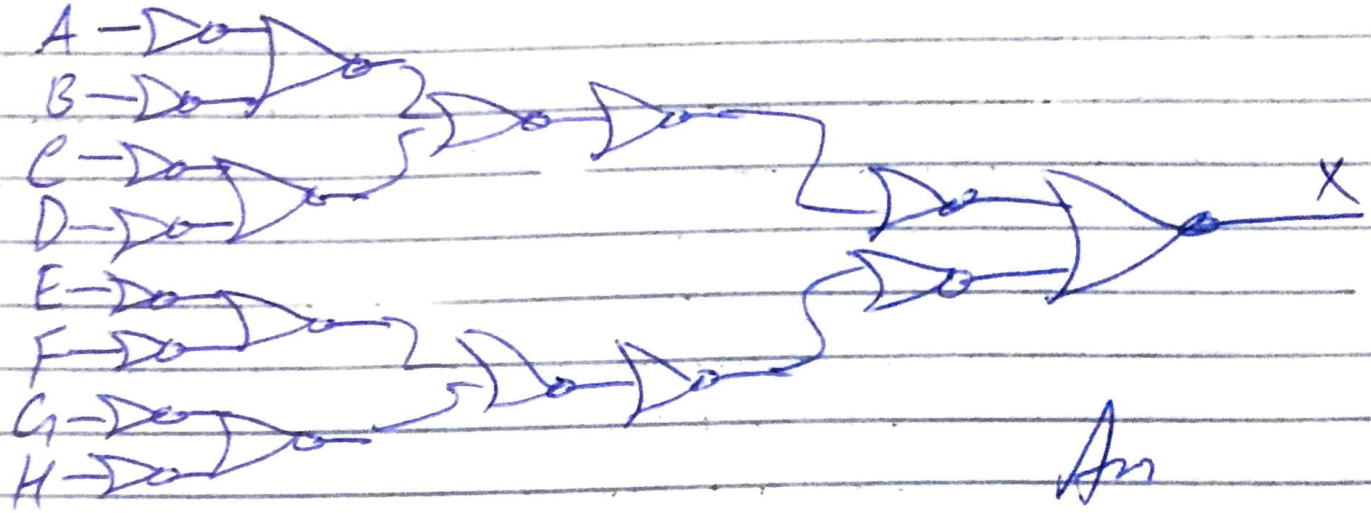

Ans Q 16:

$$X = \overline{(AB + CD)(EF + GH)}$$

Ans

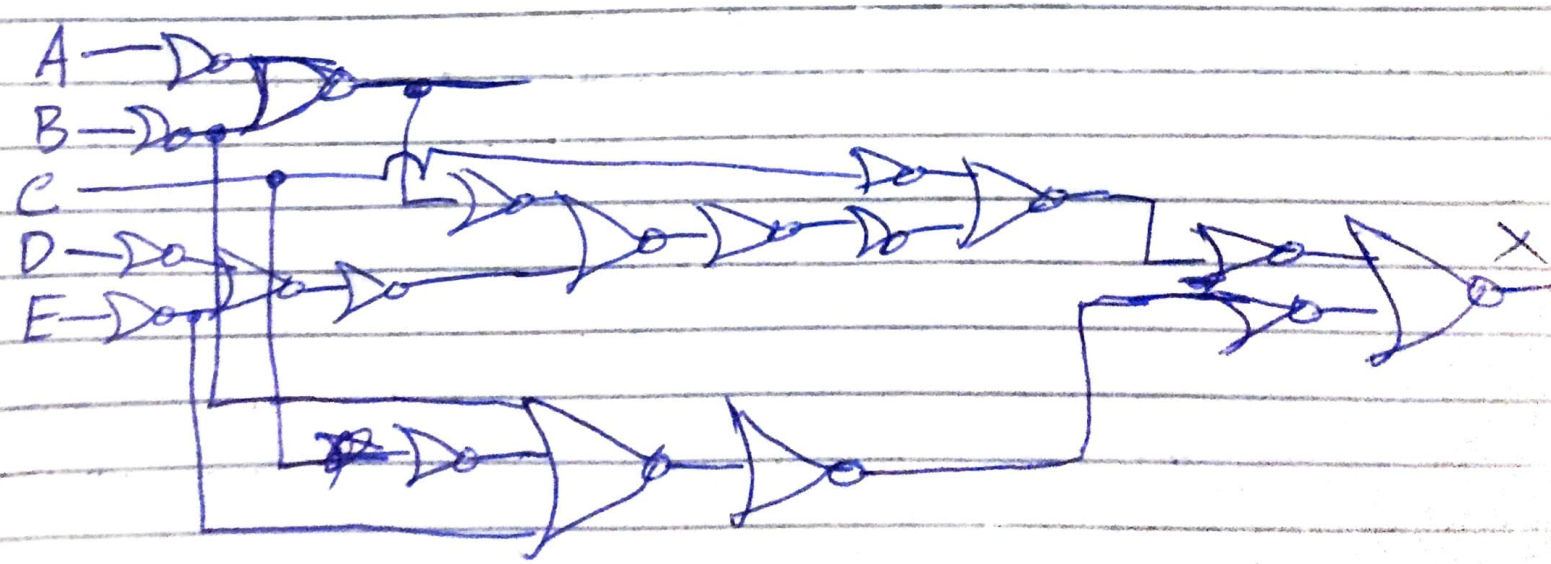

Ans Q 17:

$$X = AB[C(\overline{DE} + \overline{AB}) + B\overline{CE}]$$

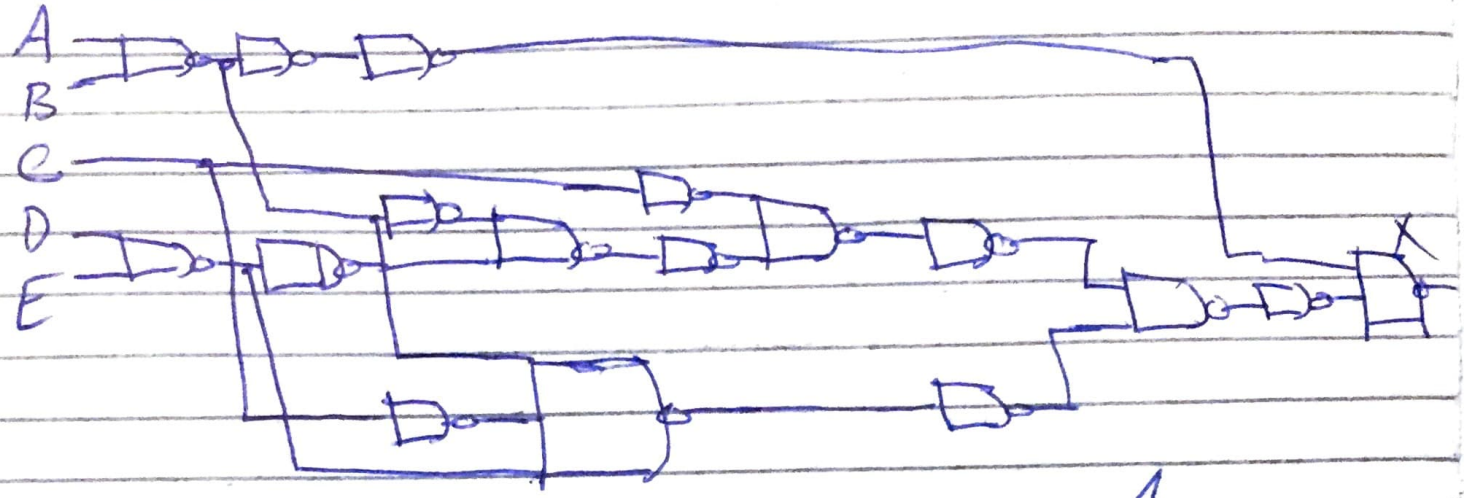

Ans Q 18:

$$X = AB[C(\overline{DE} + \overline{AB}) + \overline{BCE}]$$

Ans

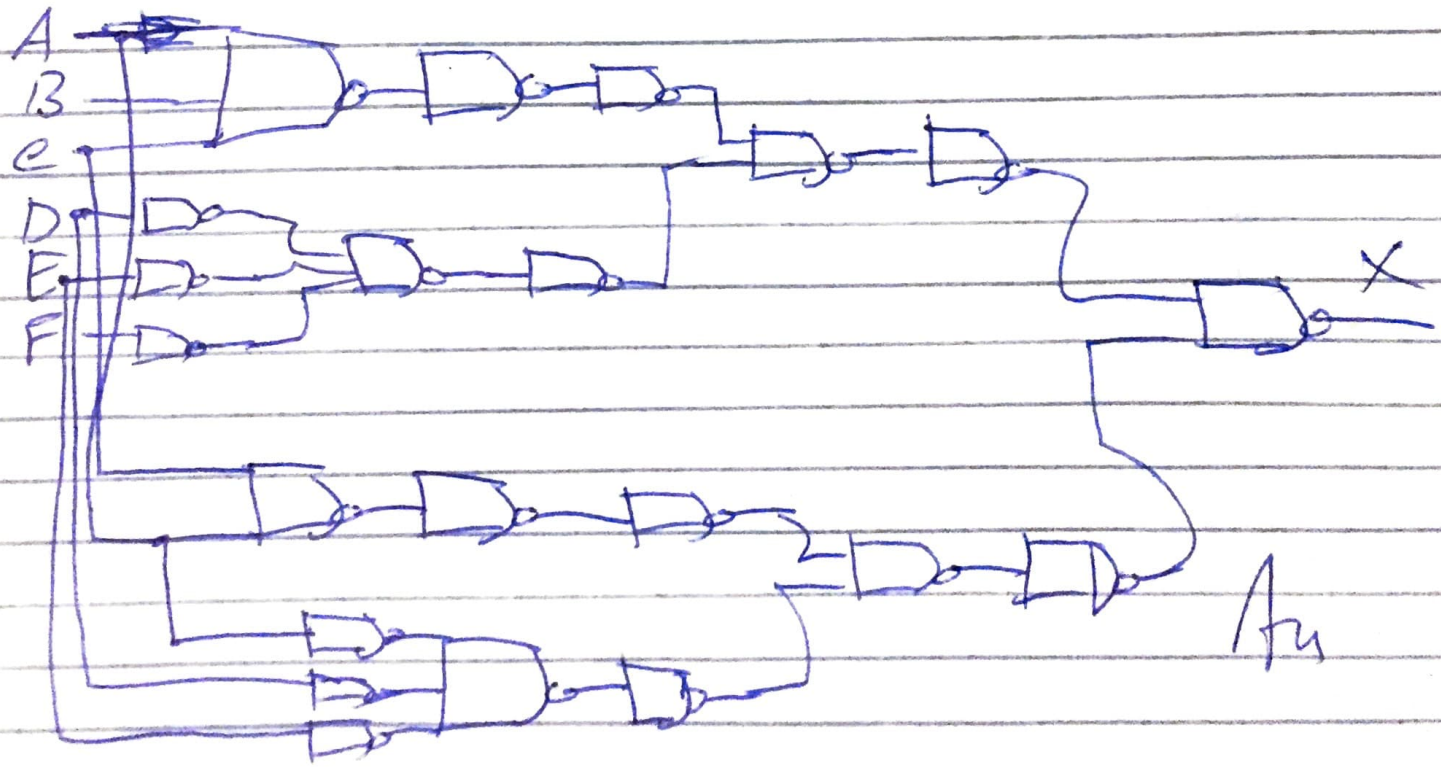

Ans Q 19:

$$X = ABC(D+E+F) + AC(C+D+E)$$

Ans

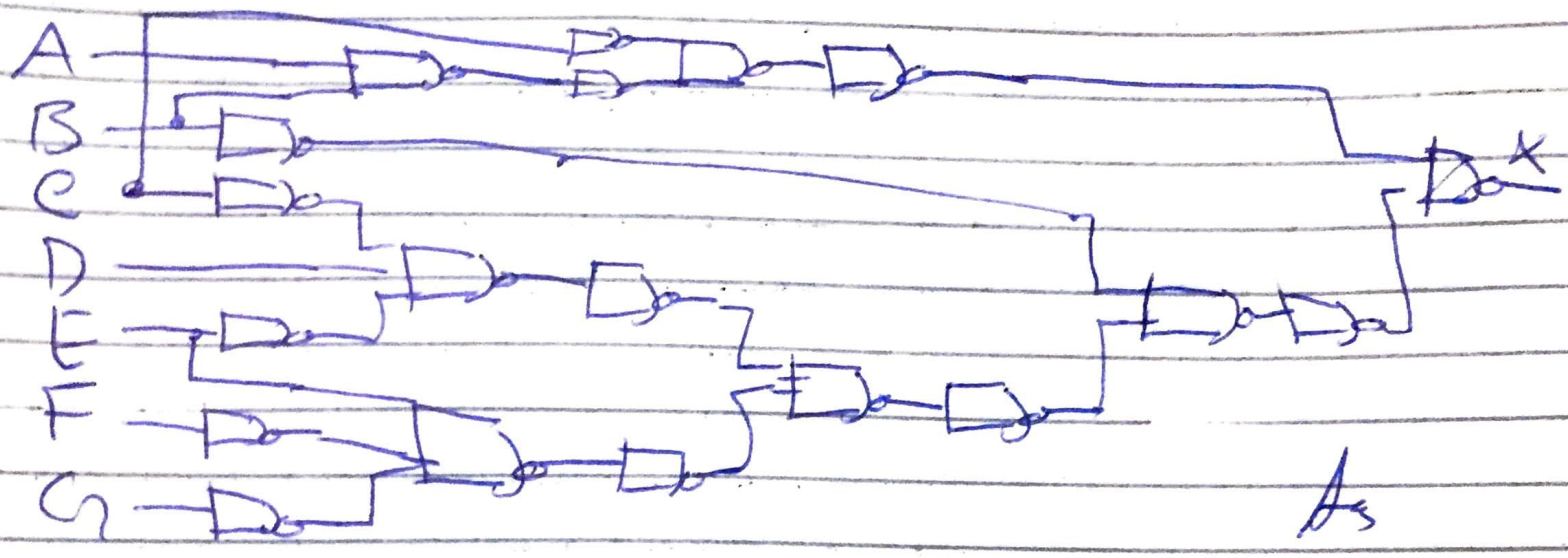

Ans Q 20:

$$X = B(C\bar{D}E + \bar{E}\bar{F}G)(\overline{AB}+C)$$

Ans

Ans Q 21:

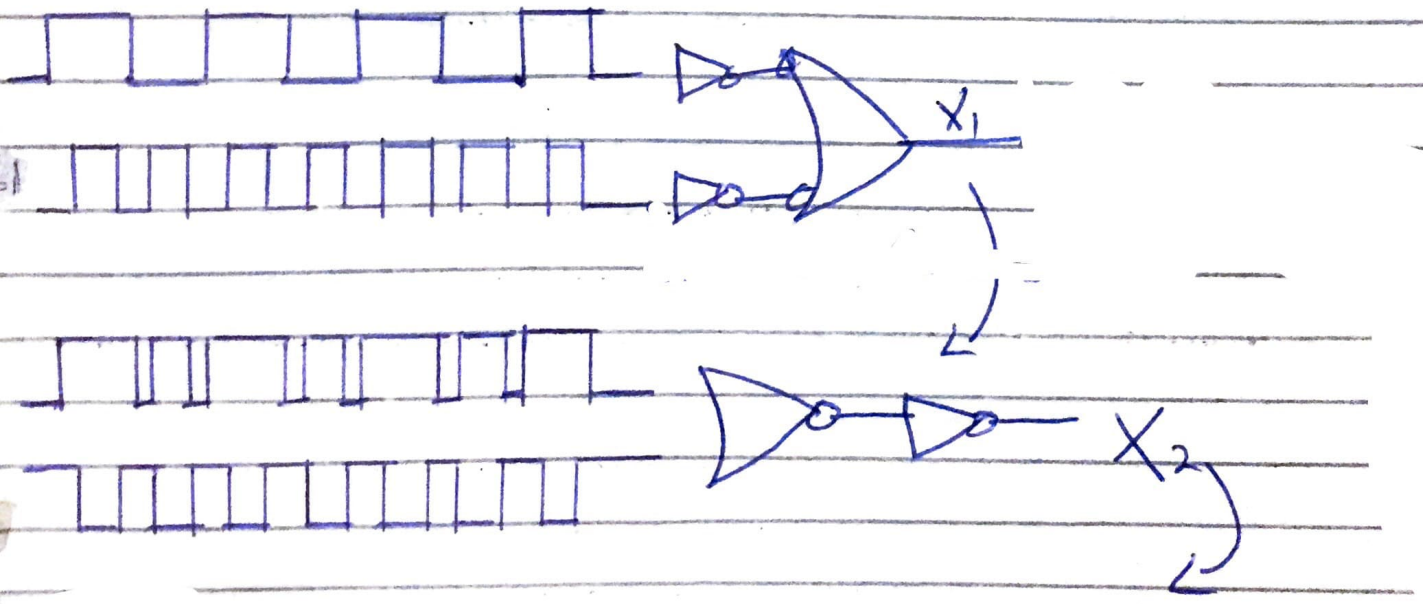

Ans

Ans Q 22:

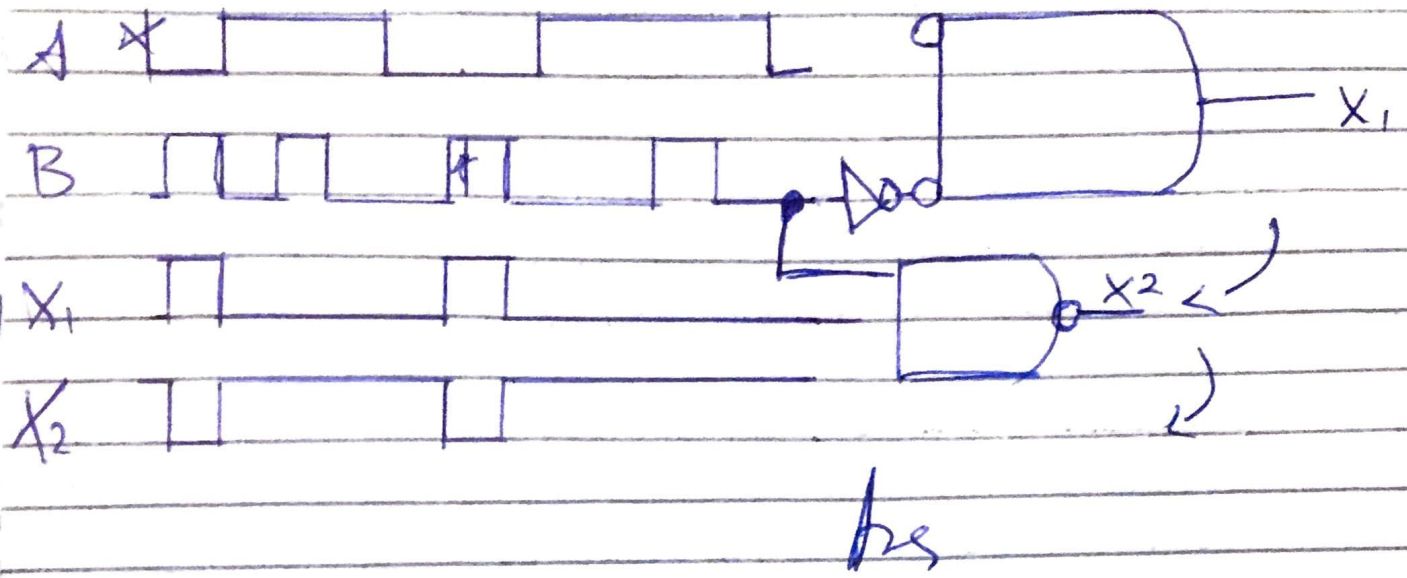

Ans Q23:

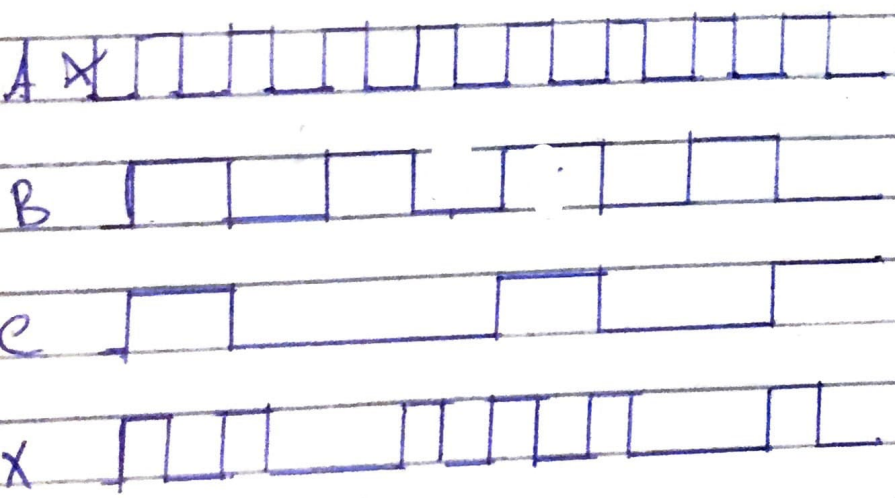

Ans Q 24:

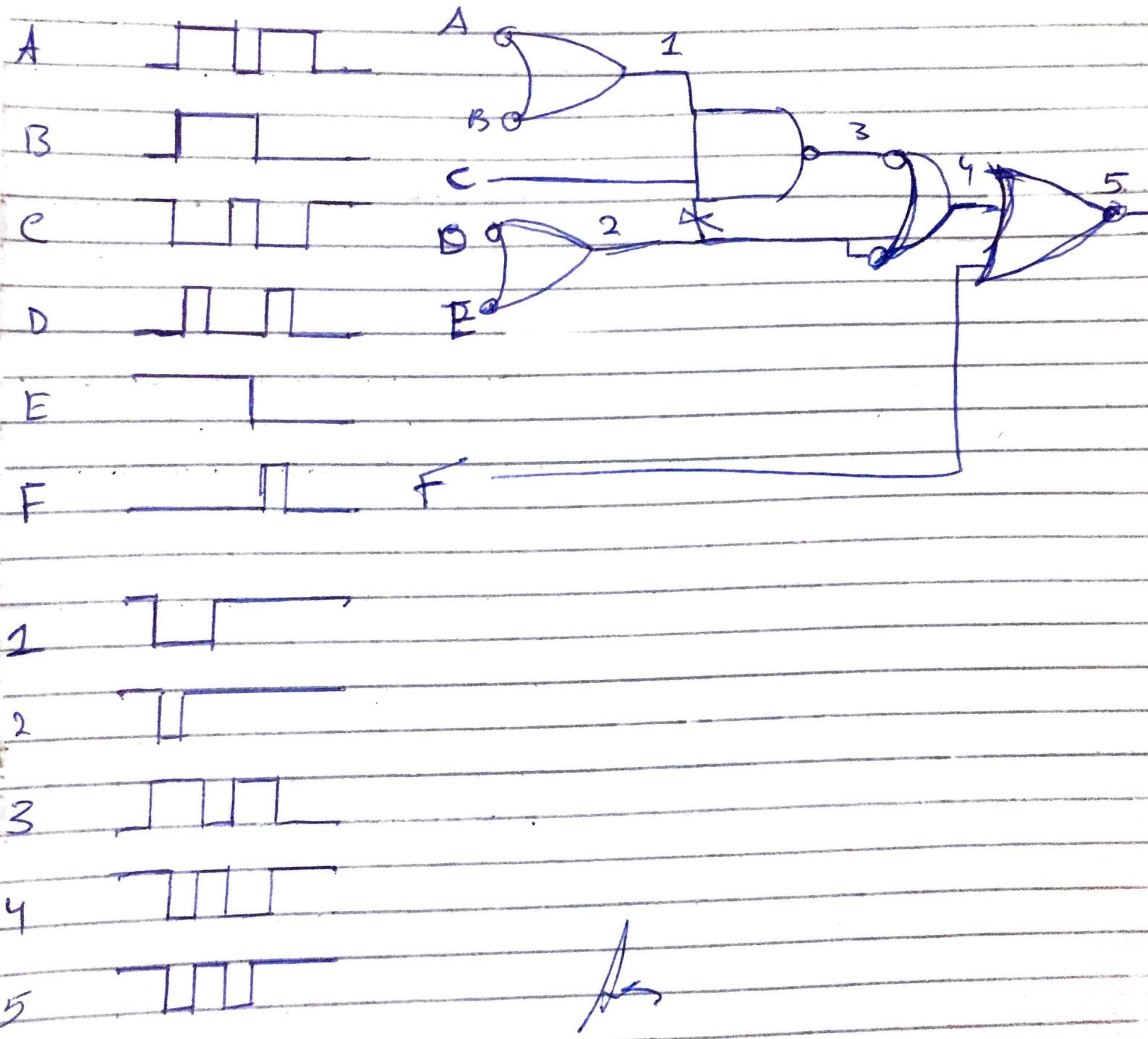